5 PERIMETER AND AREA

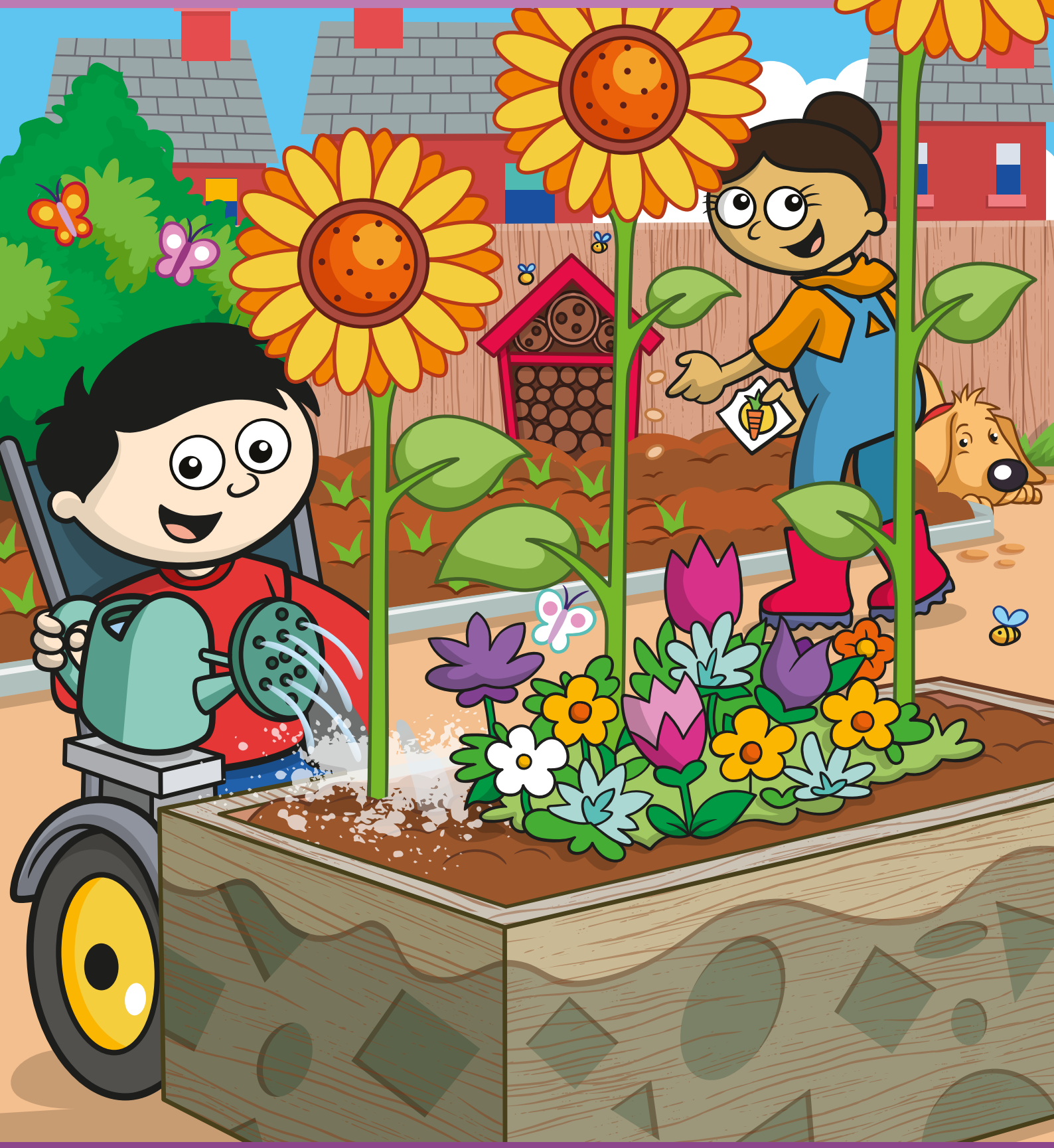

From White Rose Maths schemes for Year 5 Autumn Term

BLOCK 5 - PERIMETER AND AREA

1

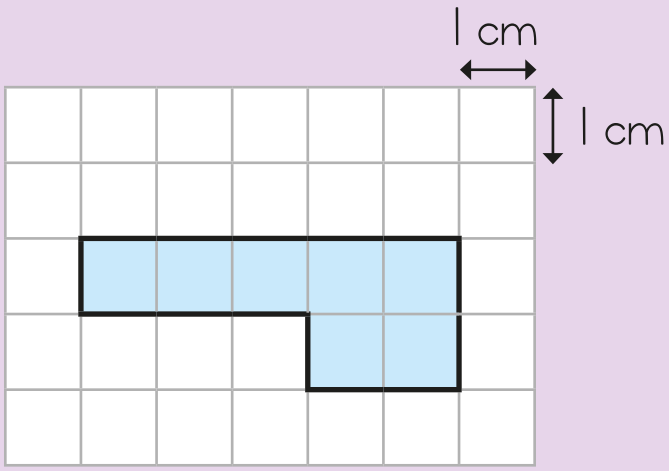

The shape is drawn on a centimetre square grid.

What is the area of the shape? ☐ cm^2

What is the perimeter of the shape? ☐ cm

2

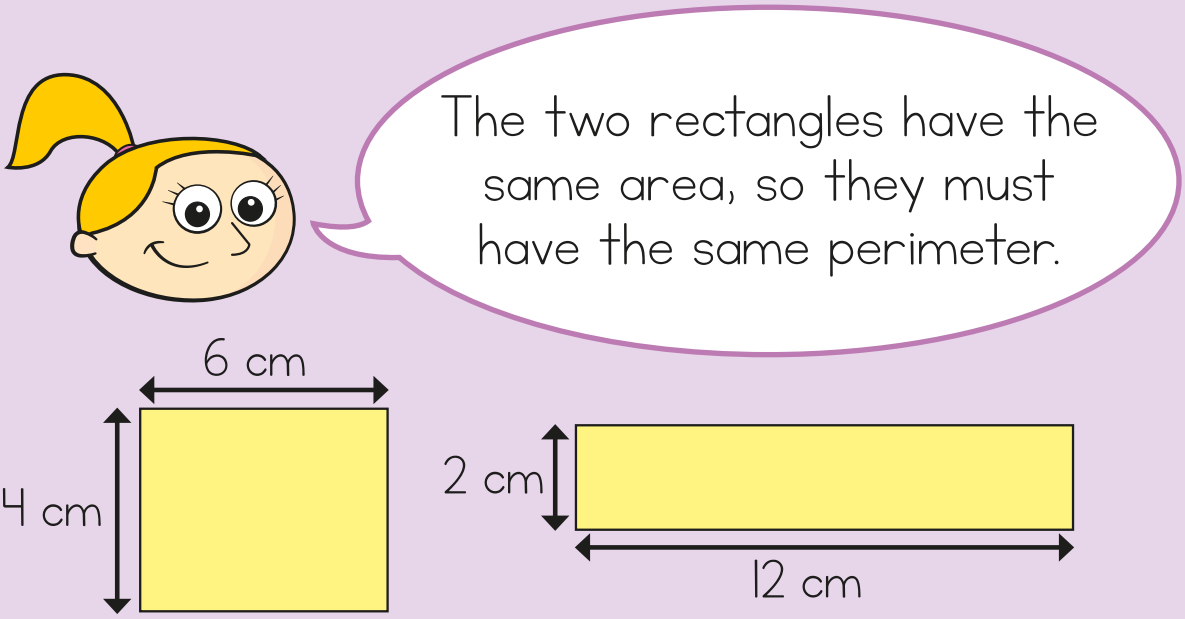

Explain why Eva is wrong.

© White Rose Maths 2020

3

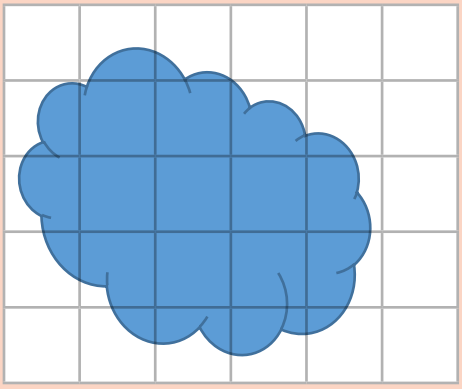

Estimate, in squares, the area of the shape.

squares

4

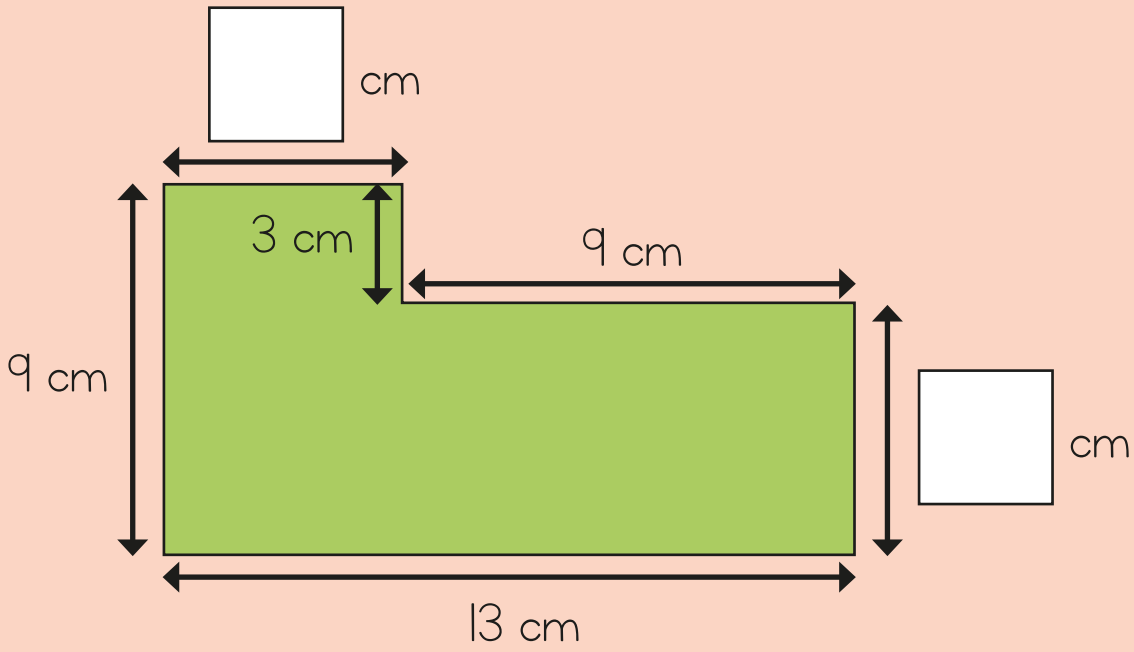

Fill in the missing lengths.

Work out the perimeter of the shape.

© White Rose Maths 2020

5

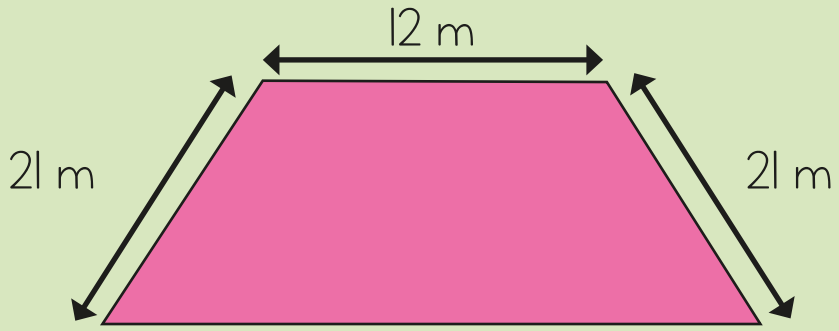

The perimeter of the shape is 70 m.

Work out the missing length.

6

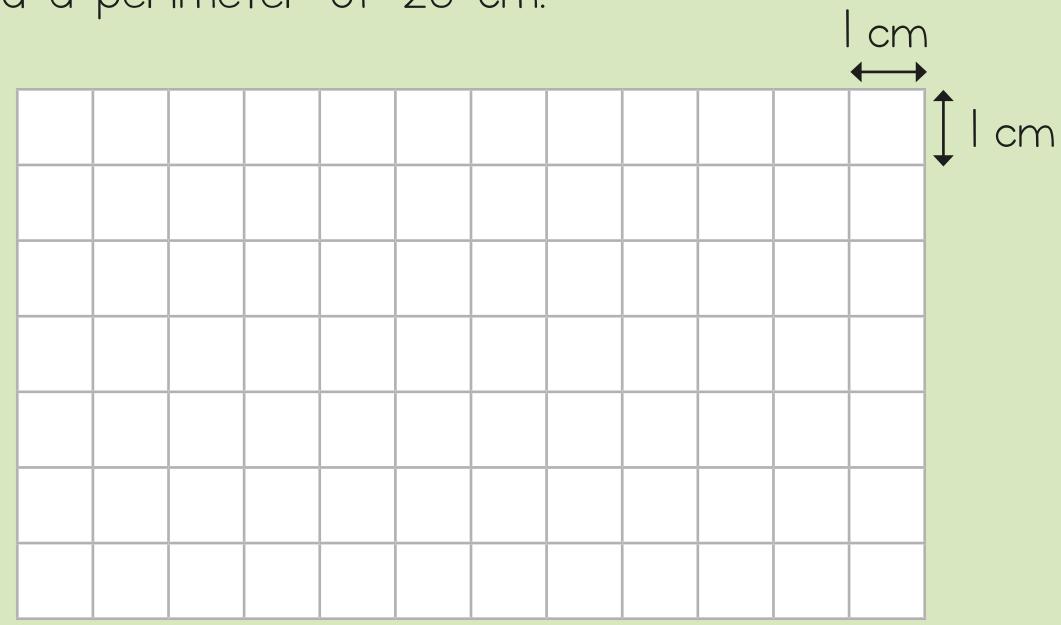

Draw a rectangle that has an area of 30 cm^2 and a perimeter of 26 cm.

© White Rose Maths 2020

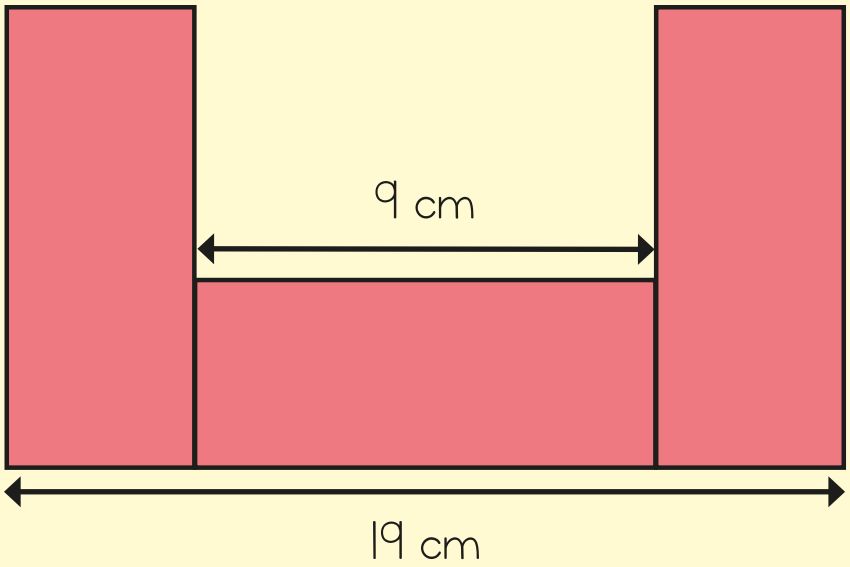

7 The shape is made up of three identical rectangles.

Work out the area of the shape.

© White Rose Maths 2020

8

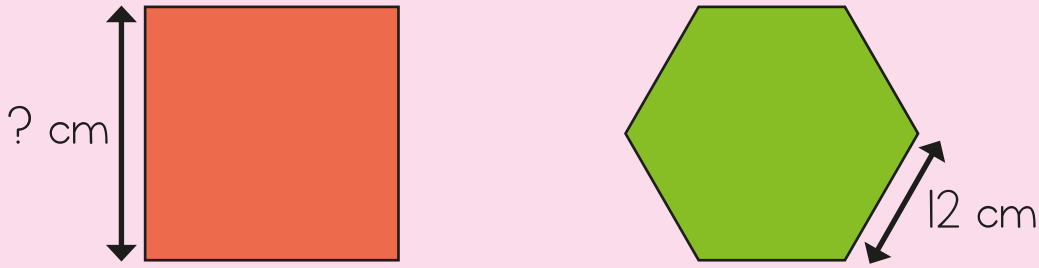

The square and the regular hexagon have the **same** perimeter.

Work out the length of one side of the square.

9

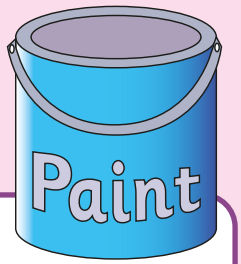

Ms Hall wants to paint a wall measuring 4 m by 9 m.

Each tin of paint covers 5 m^2

How many tins of paint will she need?

© White Rose Maths 2020

10

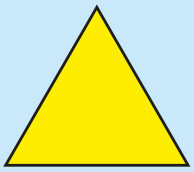

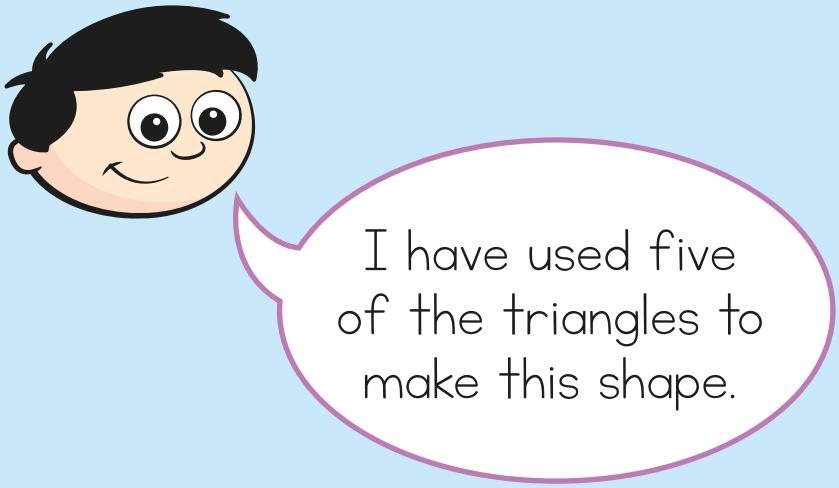

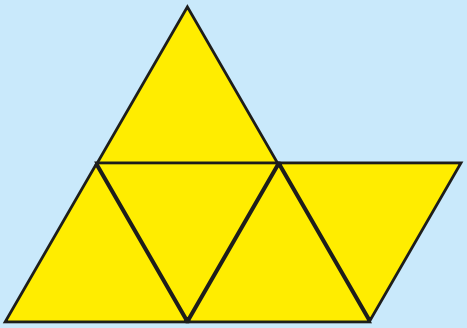

An equilateral triangle has a perimeter of 18 cm.

What is the perimeter of the new shape Dexter has made?

© White Rose Maths 2020

Answers

1. 7 cm^2
   14 cm

2. Eva is wrong because although the areas are equal, the perimeter of the first rectangle is 20 cm and the second is 28 cm.

3. 14 squares

4. 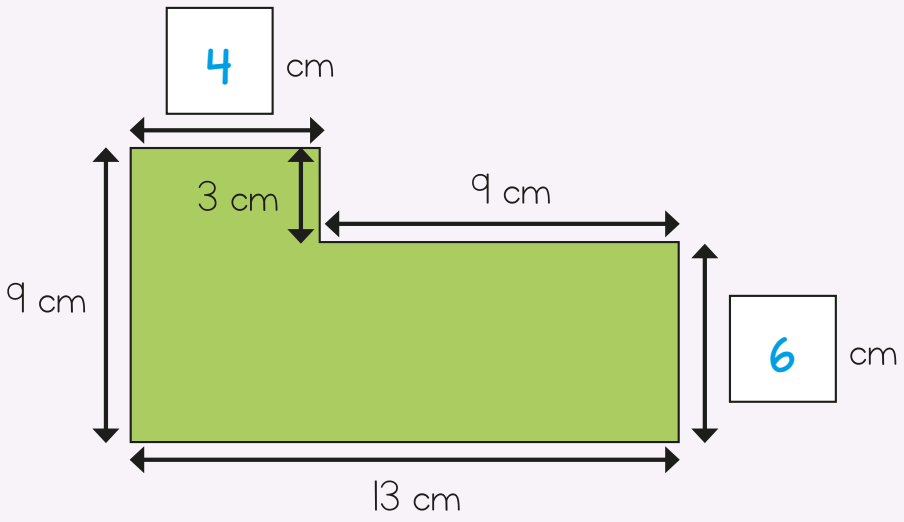

   perimeter = 44 cm

5. 16 m

6. 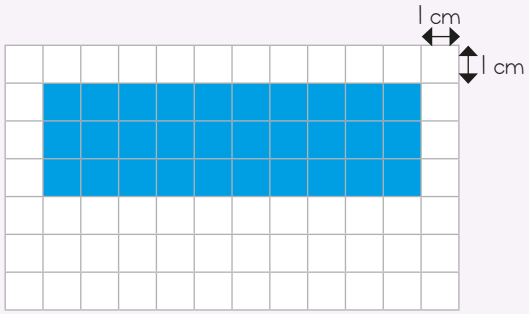

7. 135 cm^2

8. 18 cm

9. 8 tins

10. 42 cm

© White Rose Maths 2020