4 AREA

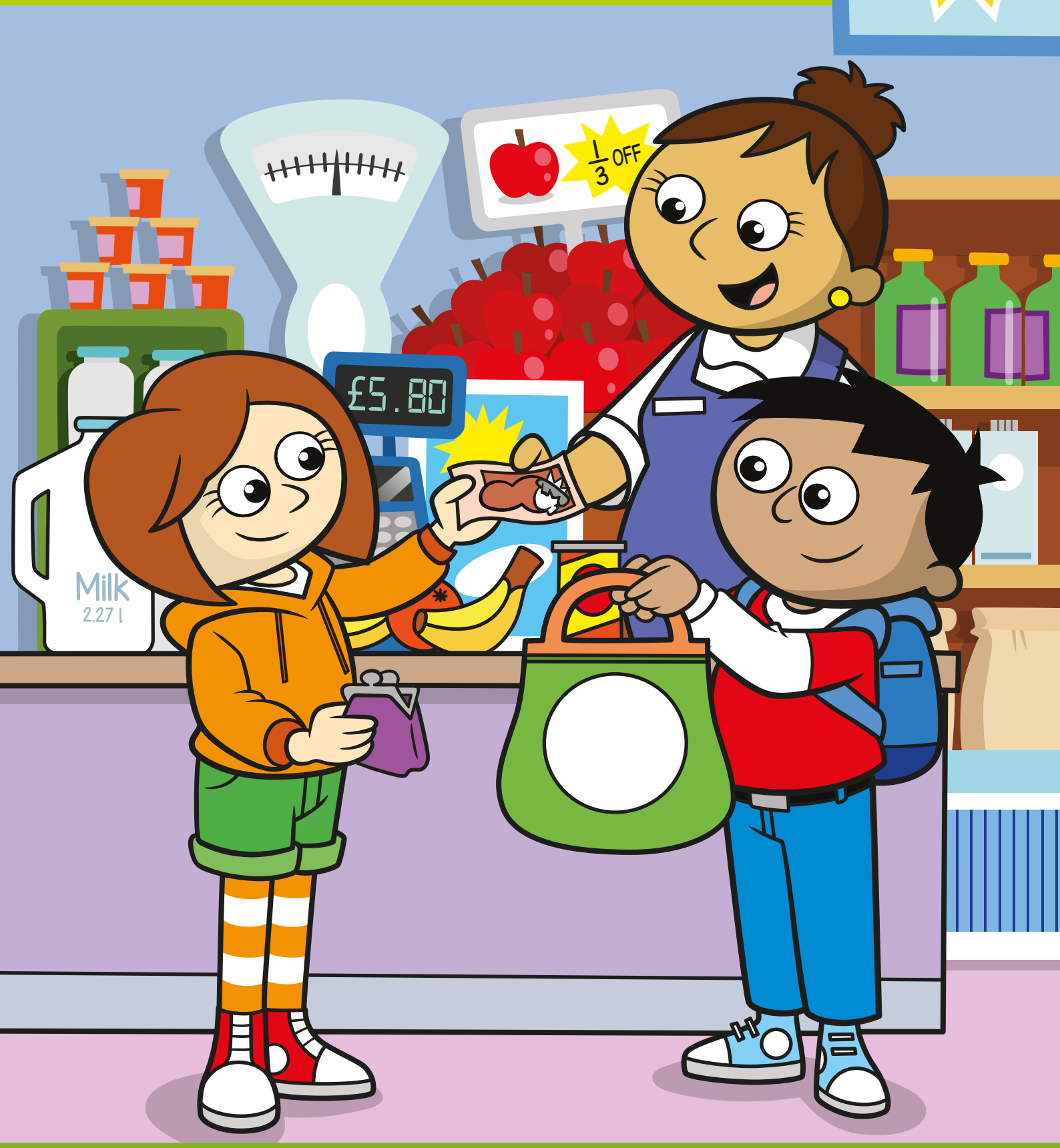

From White Rose Maths schemes for Year 4 Spring Term

BLOCK 2 - AREA

1 Tick the shape with the greater area.

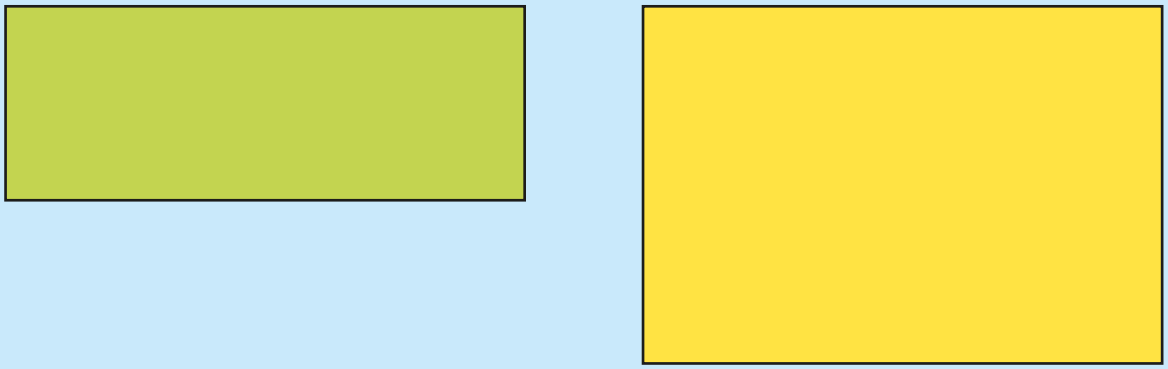

2 Match each shape to its area.

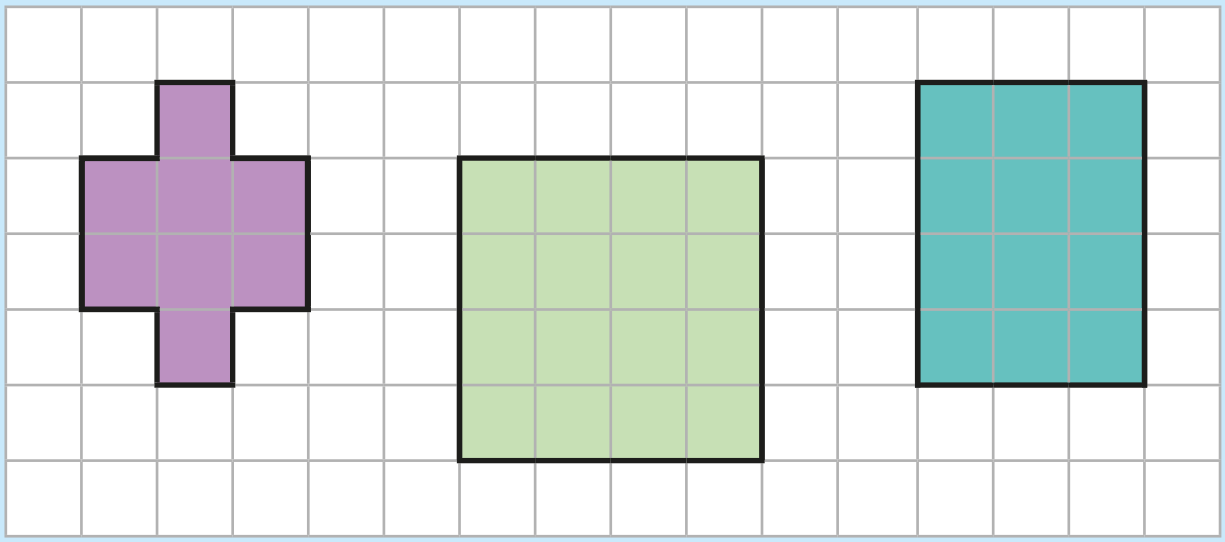

16 squares

8 squares

12 squares

© White Rose Maths 2020

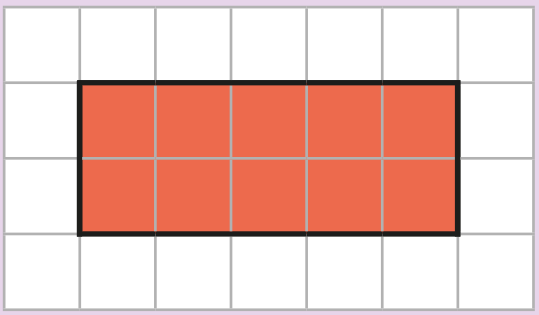

3 What is the area of the rectangle?

squares

Explain how you worked out your answer.

4 Draw two different shapes with an area of 12 squares.

© White Rose Maths 2020

5

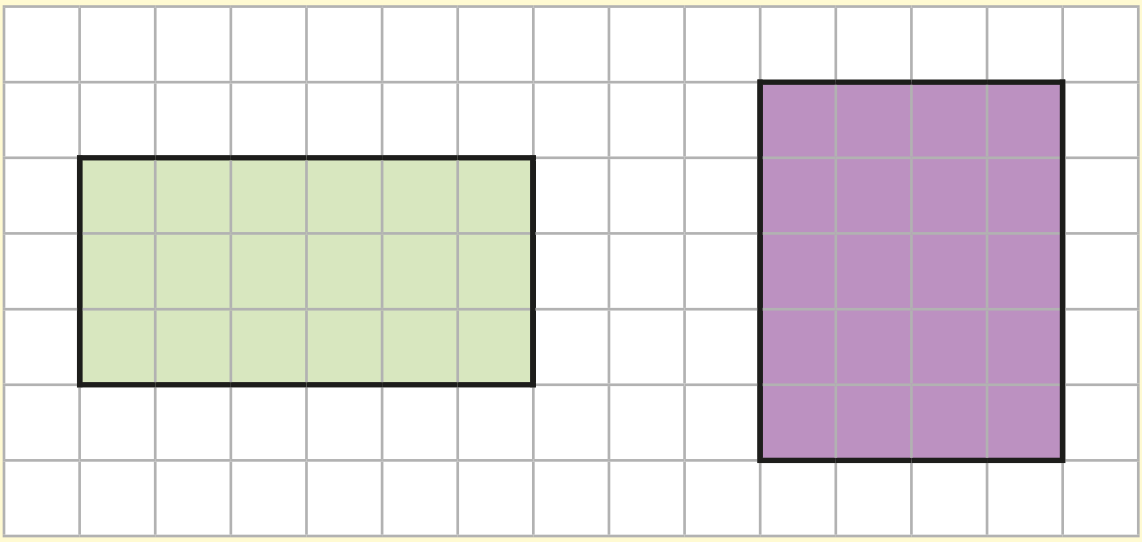

Tick the shape with the greater area.

Explain your answer.

6

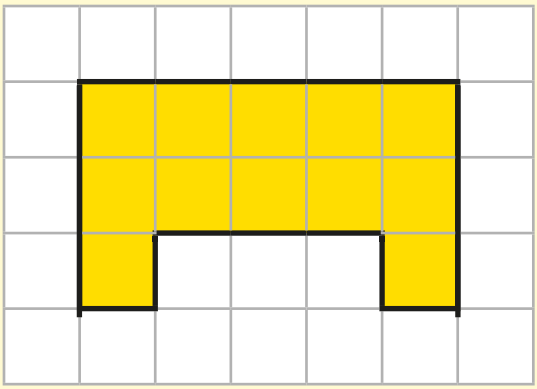

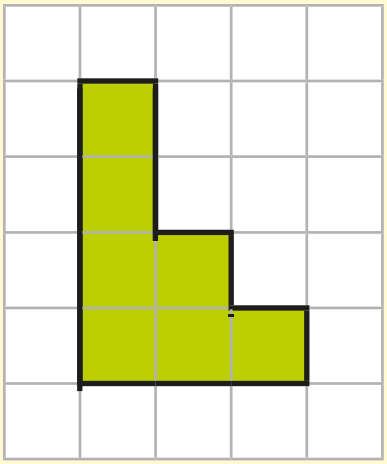

What is the area of each shape?

squares

squares

© White Rose Maths 2020

7

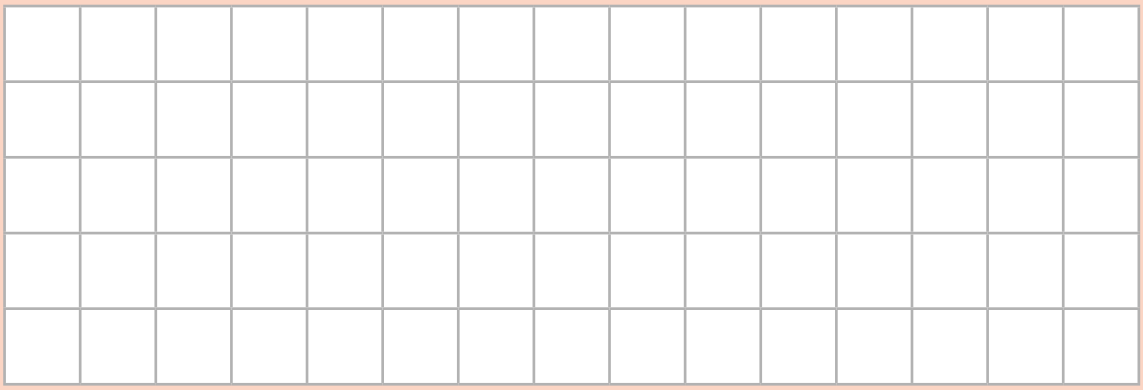

Draw a rectangle with an area of 14 squares.

8

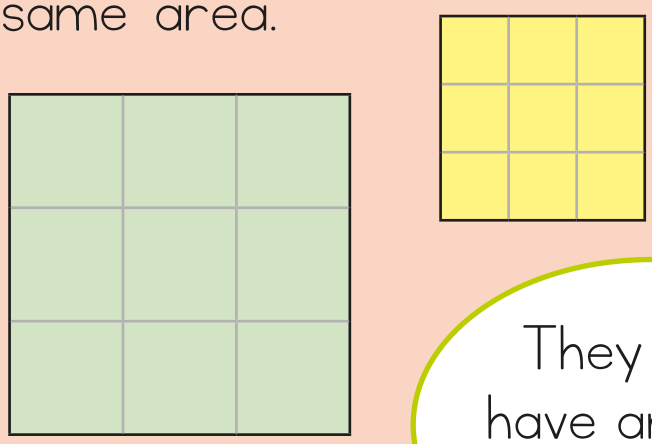

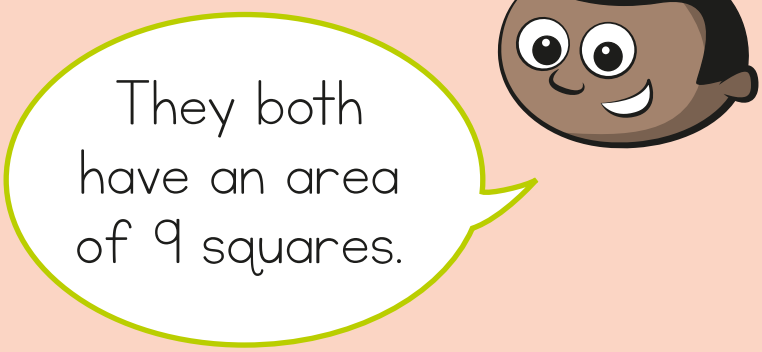

Mo thinks these two shapes have the same area.

Is Mo correct? Explain your answer.

© White Rose Maths 2020

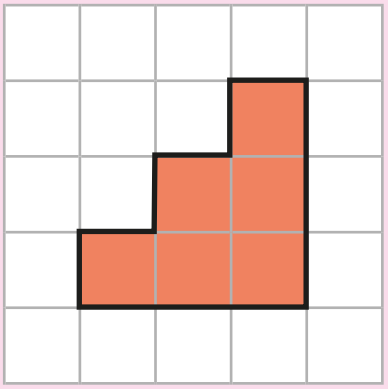

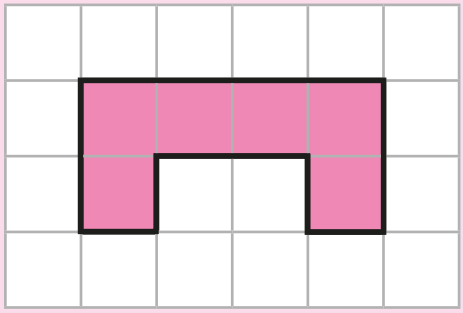

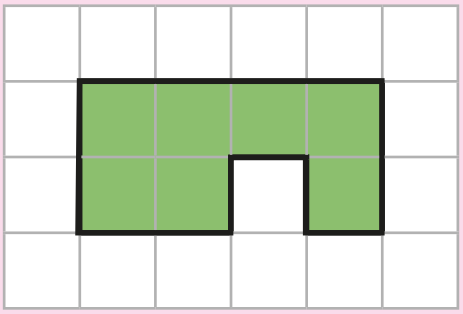

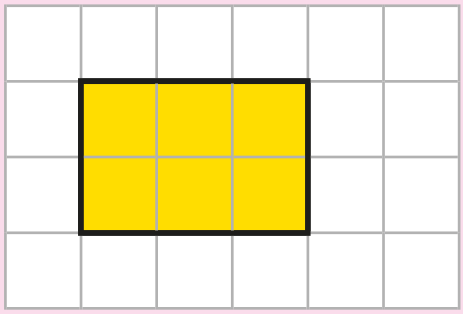

9 Write <, > or = to compare the areas.

© White Rose Maths 2020

Answers

1

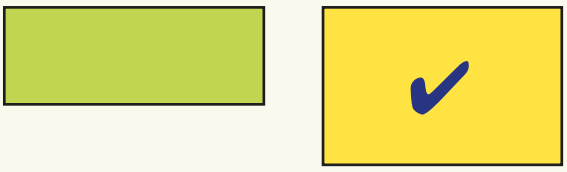

2

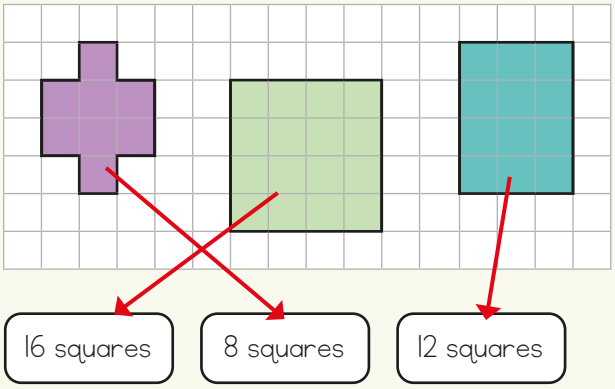

3 10 squares

4

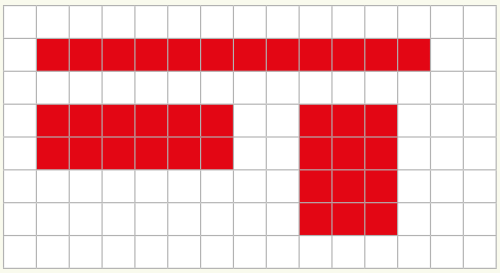

5

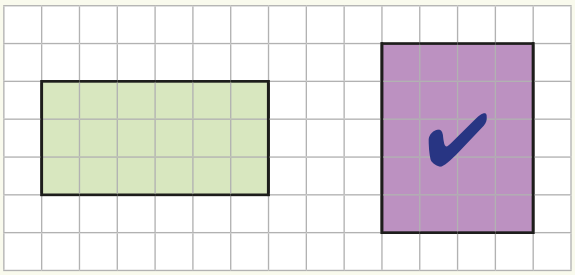

The purple shape has the greater area because it has an area of 20 squares, while the green shape has an area of 18 squares.

6 12 squares, 7 squares

© White Rose Maths 2020

7

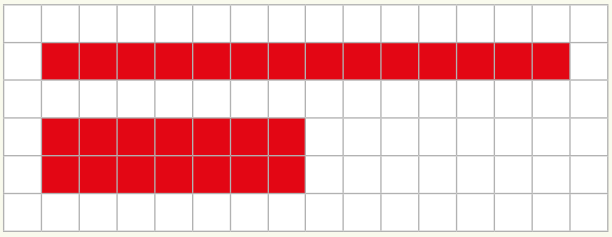

8 No. Although both shapes have 9 squares, the green squares are bigger, so the green shape has a greater area.

9

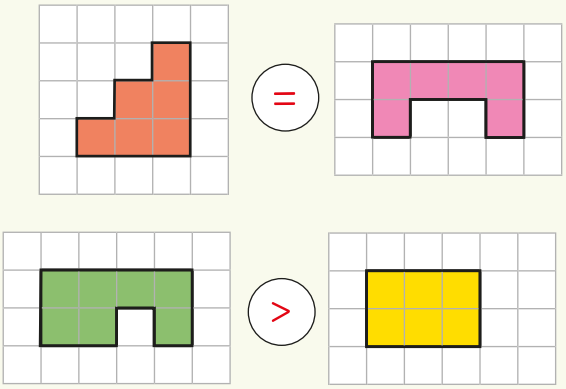

© White Rose Maths 2020