2 FRACTIONS

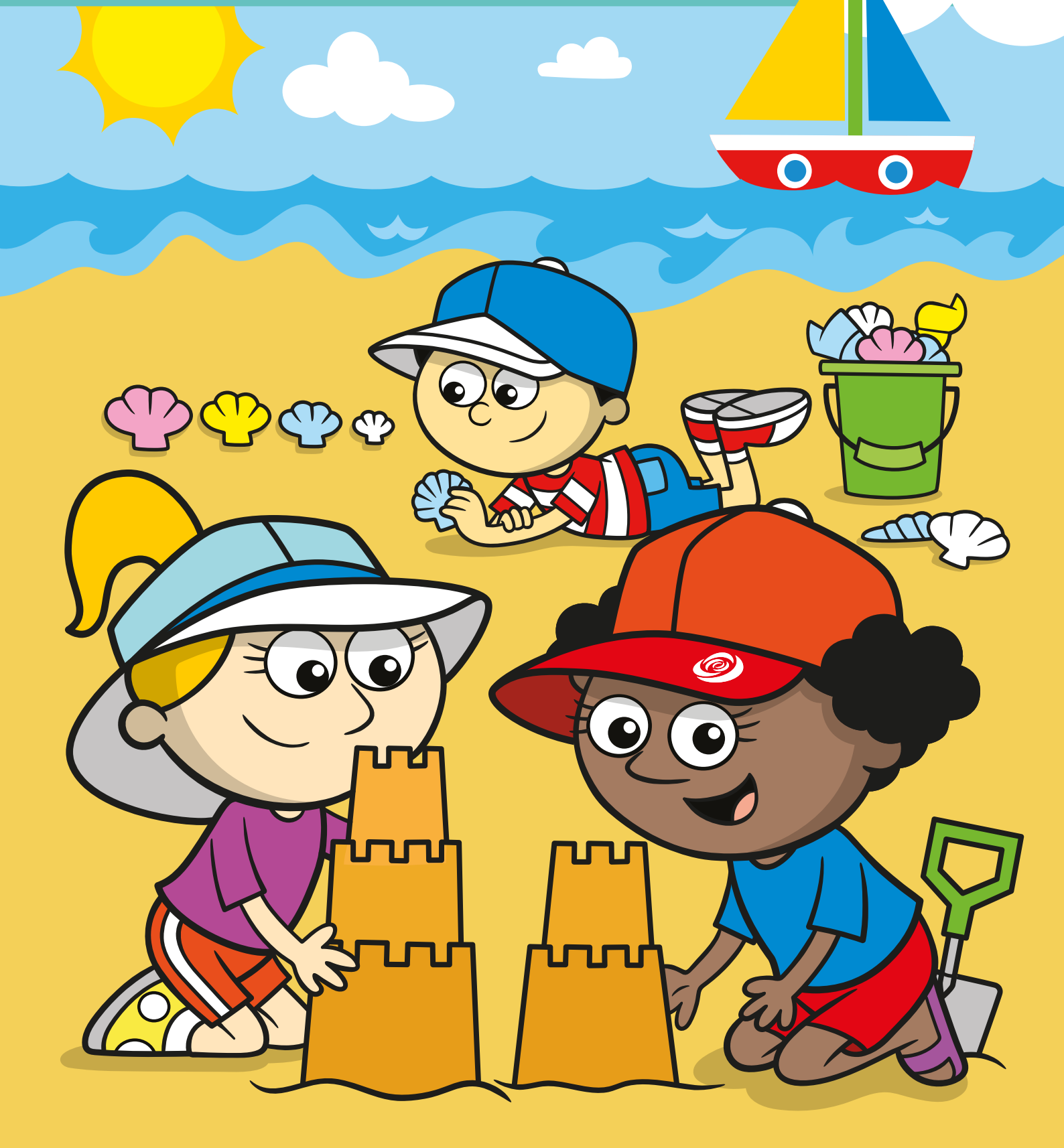

From White Rose Maths schemes for Year 2 Spring Term

BLOCK 4 - FRACTIONS

1 Match the fractions to the labels.

$\frac{1}{2}$	one third
$\frac{1}{3}$	one quarter
$\frac{1}{4}$	one half

2 Circle the images that show one half.

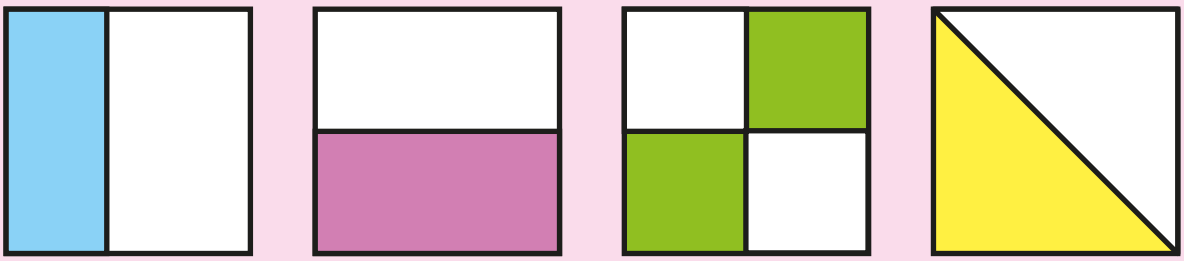

Circle the images that show one third.

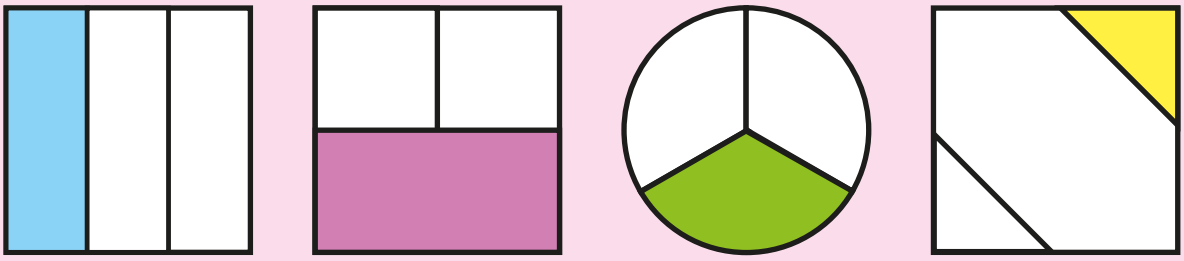

© White Rose Maths 2020

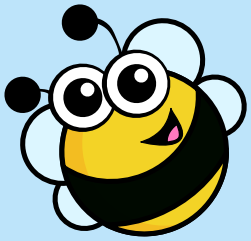

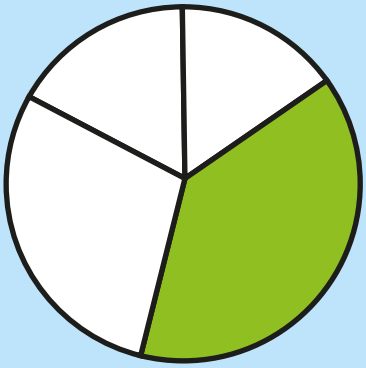

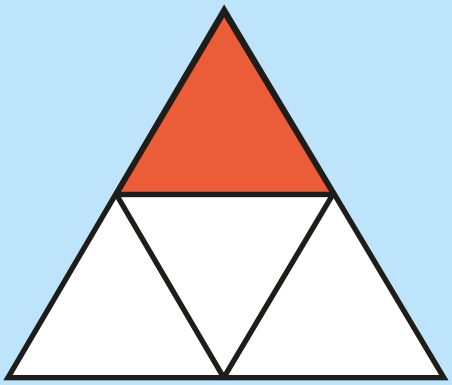

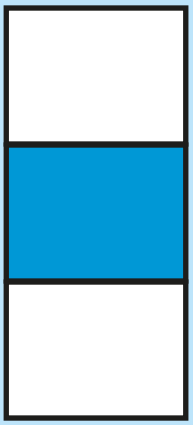

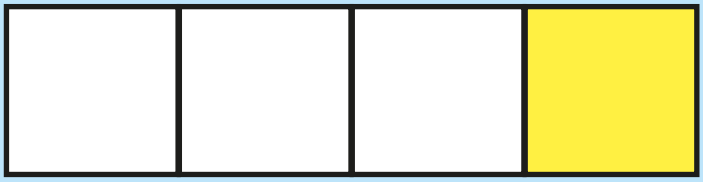

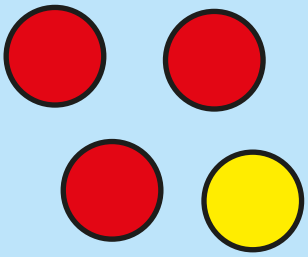

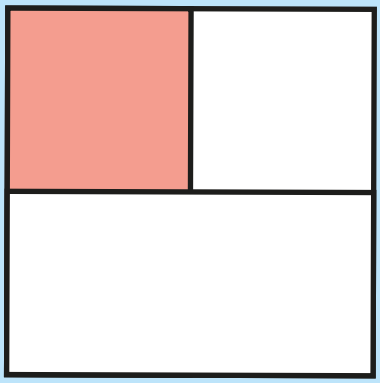

3 Circle the images that show $\frac{1}{4}$

© White Rose Maths 2020

4

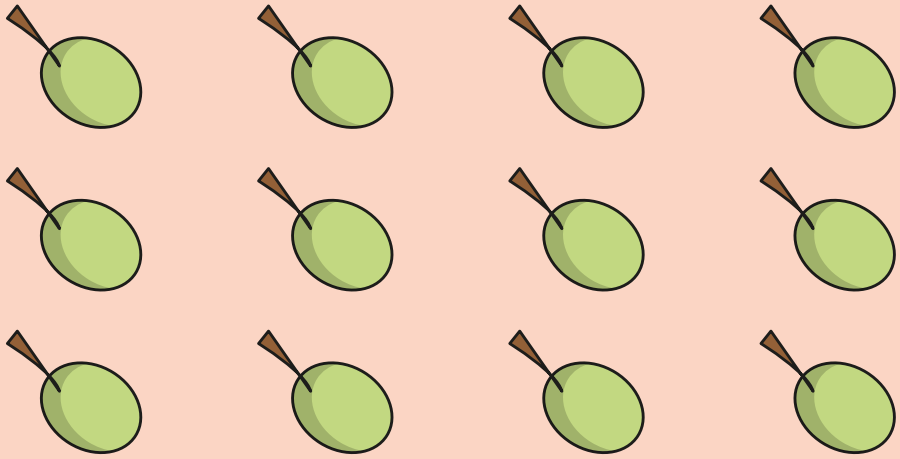

Each child has 12 grapes.

Whitney eats $\frac{1}{2}$ of her grapes.

How many grapes does Whitney eat?

☐ grapes

Sam eats $\frac{1}{4}$ of the grapes.

How many grapes does Sam eat?

☐ grapes

Mo eats $\frac{1}{3}$ of the grapes.

How many grapes does Mo eat?

☐ grapes

© White Rose Maths 2020

5 Shade the fractions on the grids.

$\frac{1}{2}$

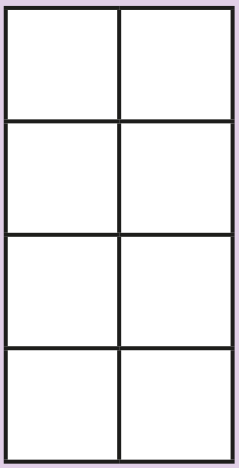

$\frac{1}{4}$

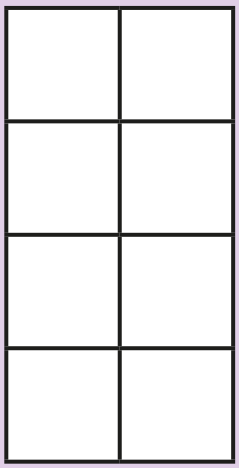

6

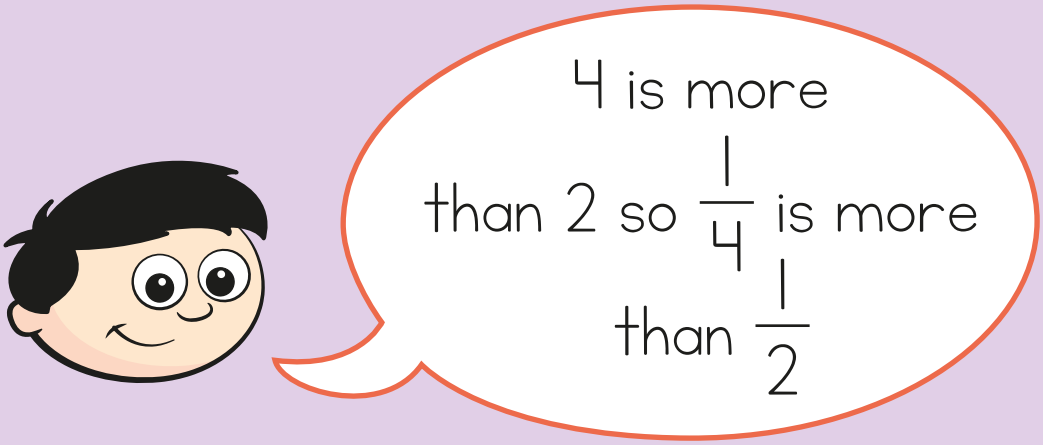

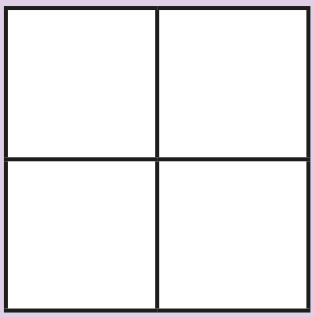

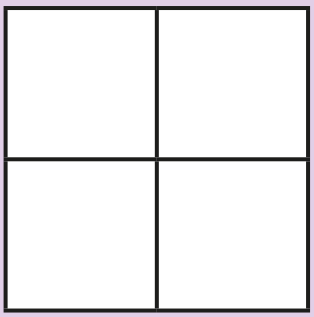

Do you agree with Dexter? _____

Explain your answer.

You can shade the grids to help you.

© White Rose Maths 2020

Answers

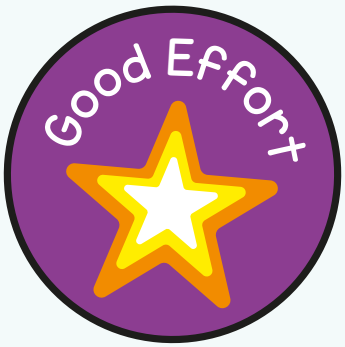

1

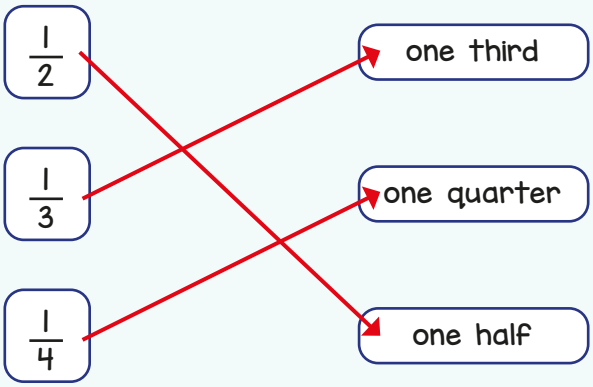

2

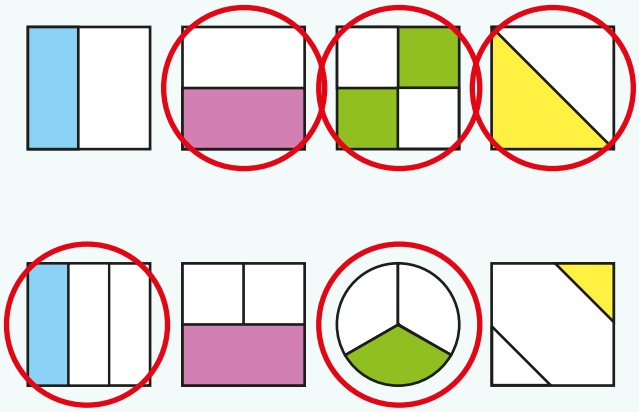

3

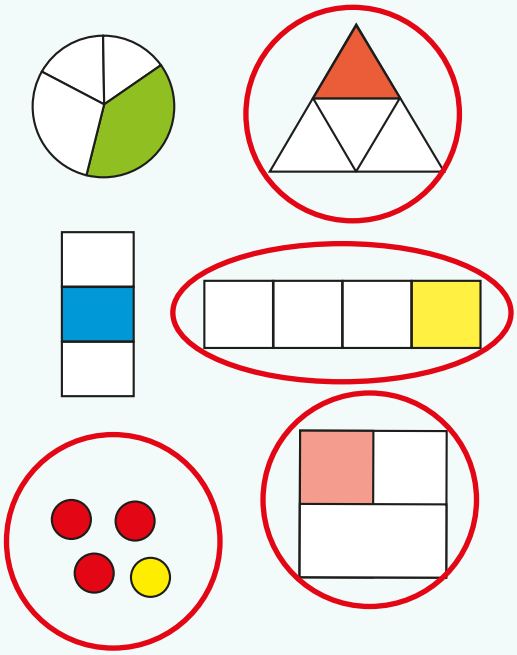

© White Rose Maths 2020

4 6 grapes
3 grapes
4 grapes

5 Any 4 boxes shaded
Any 2 boxes shaded

6

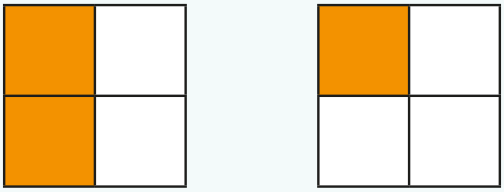

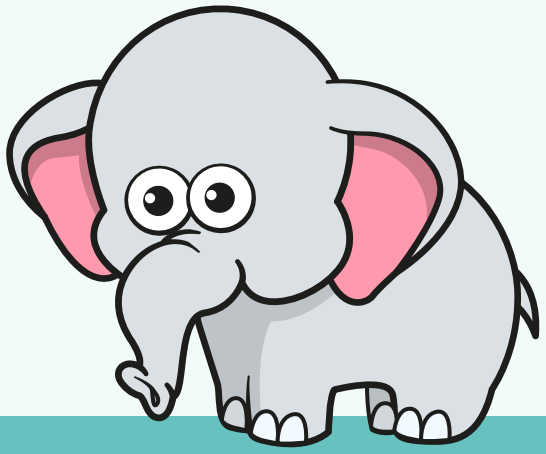

Any explanation showing that $\frac{1}{4}$ is less than $\frac{1}{2}$

© White Rose Maths 2020