2 PROPERTIES OF SHAPE

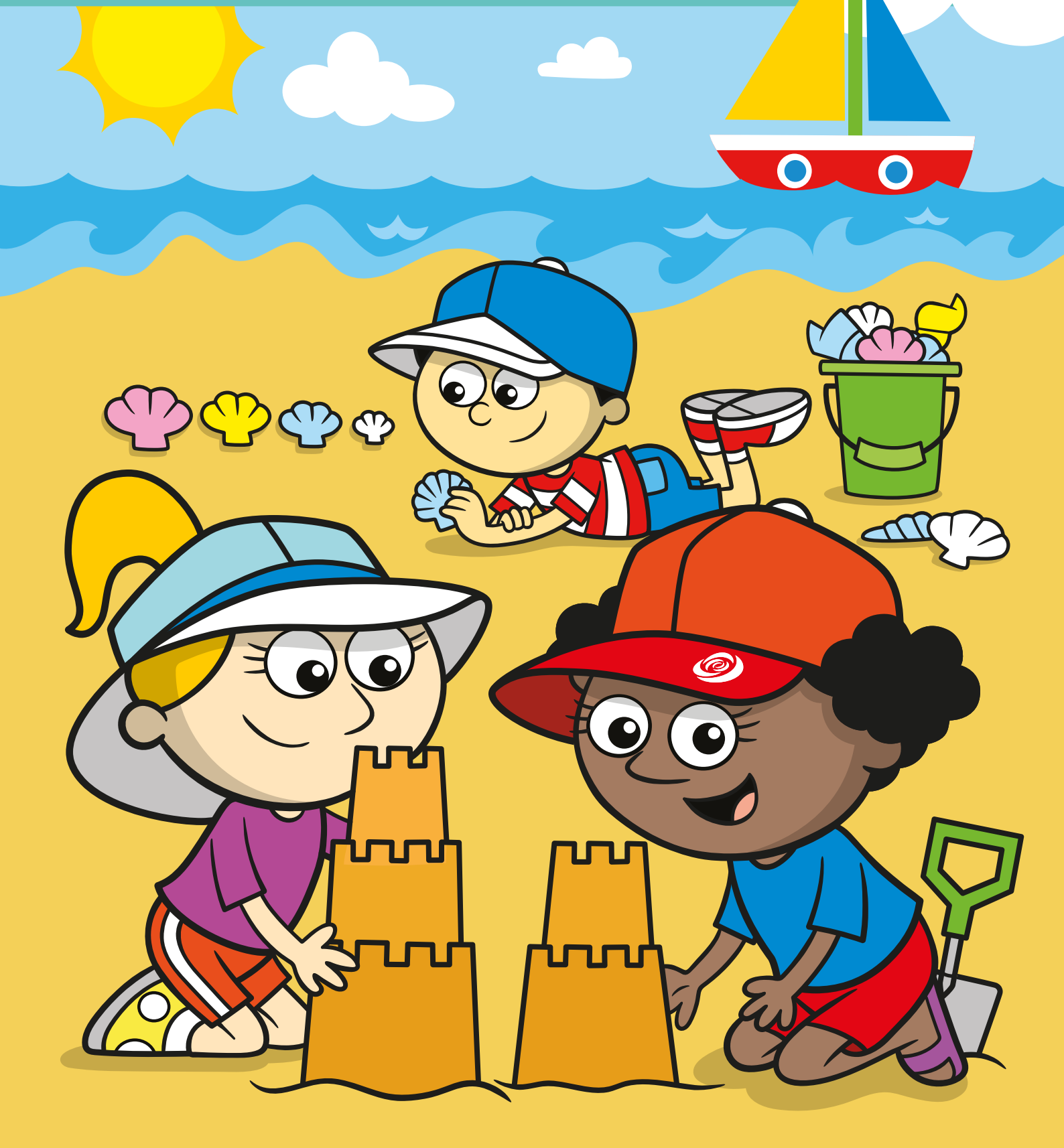

From White Rose Maths schemes for Year 2 Spring Term

BLOCK 3 - PROPERTIES OF SHAPE

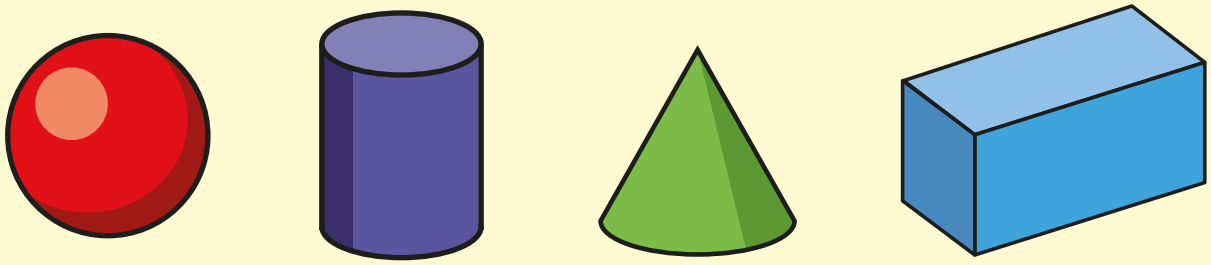

1 Match each shape to its name.

cylinder | sphere | cuboid | cone

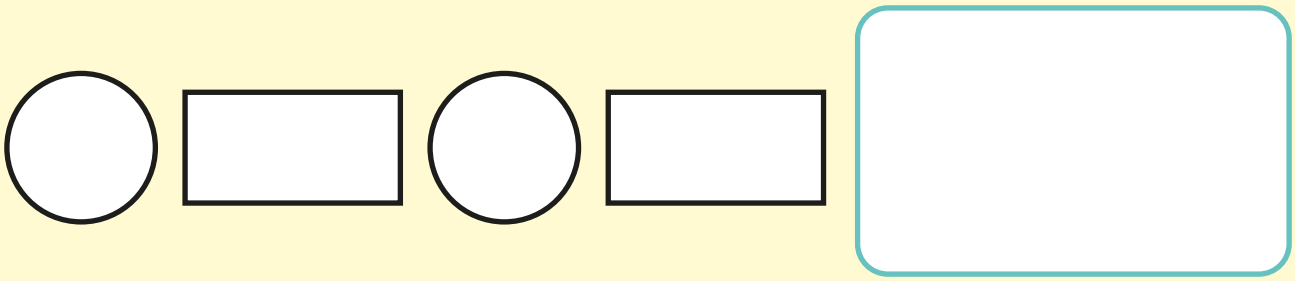

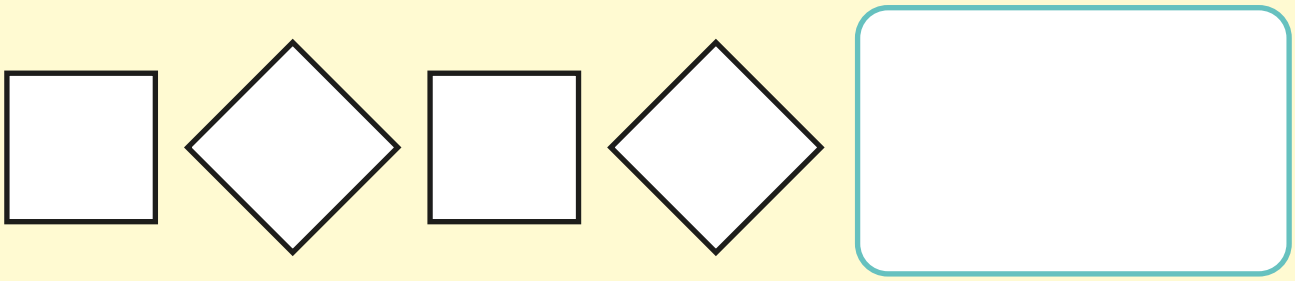

2 Draw the next two shapes in each pattern.

© White Rose Maths 2020

3

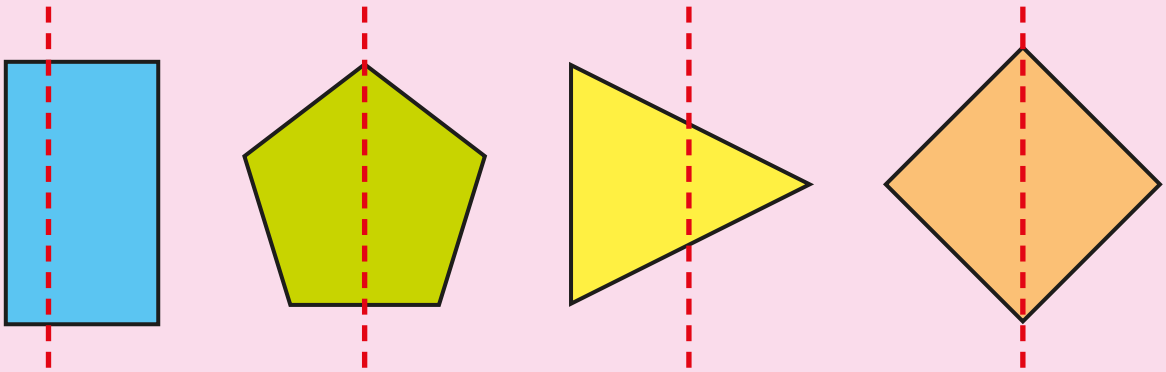

Tick the shapes with a correct line of symmetry.

4

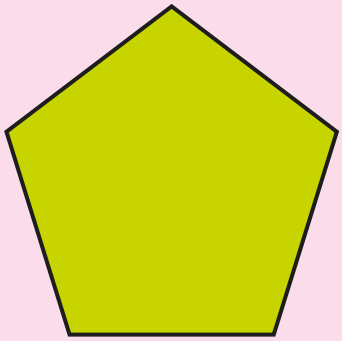

Complete the sentences.

This is a pentagon.

It has ☐ sides.

It has 5 vertices.

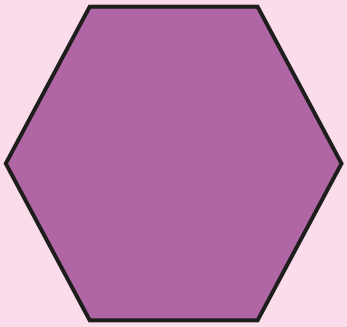

This is a _____

It has ☐ sides.

It has ☐ vertices.

© White Rose Maths 2020

5

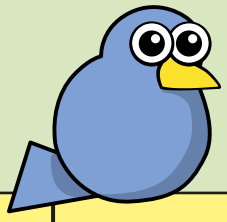

Complete the table.

Shape	Faces	Edges	Vertices
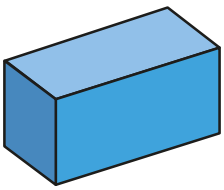 cuboid	6	12	
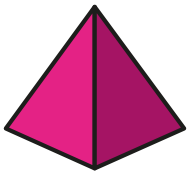 square-based pyramid	5		5

6

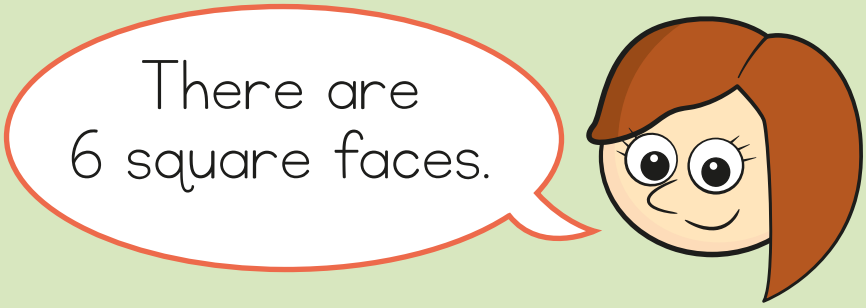

Rosie is holding a 3D shape.

She is counting the number of 2D faces.

What shape is Rosie holding?

© White Rose Maths 2020

7

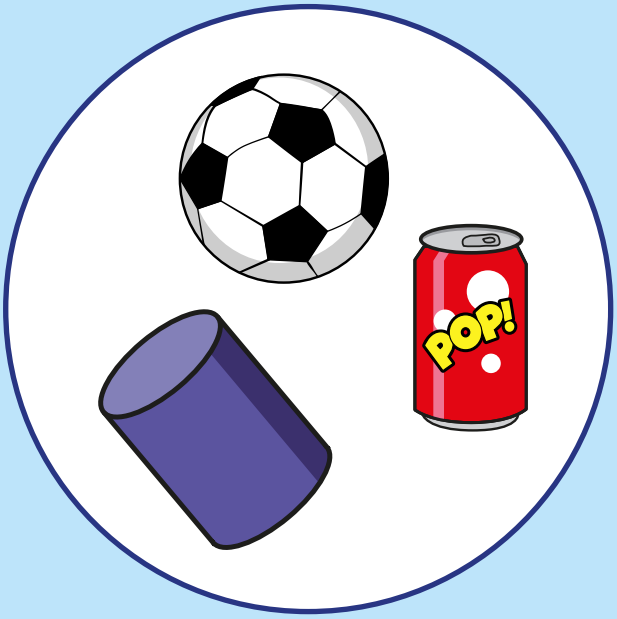

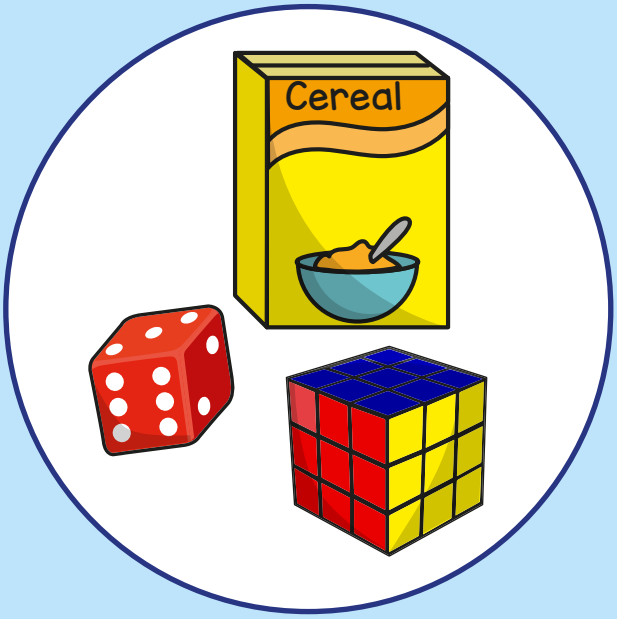

Amir has sorted some 3D shapes.

Choose the correct label for each group.

cylinders

flat faces

cubes

curved surfaces

© White Rose Maths 2020

Answers

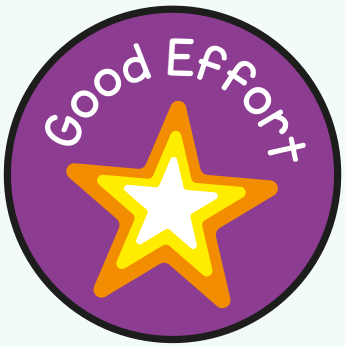

1

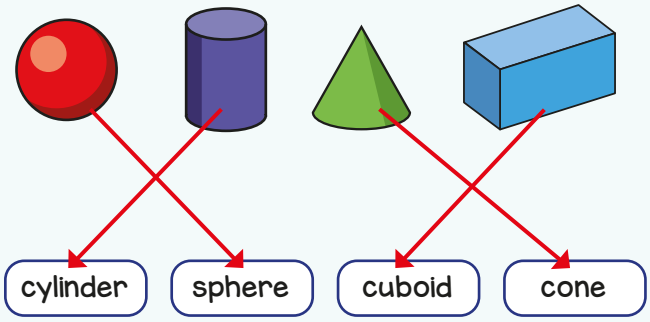

2

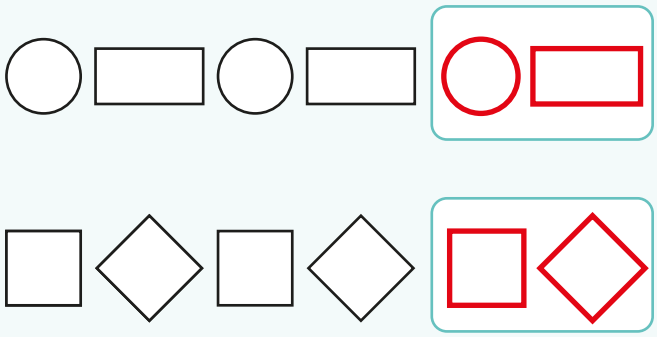

3

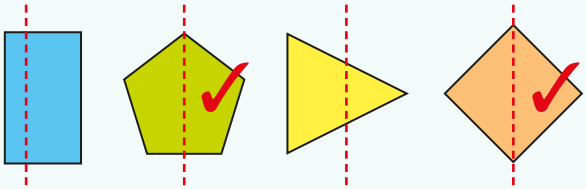

4 This is a pentagon
It has **5** sides.
It has 5 vertices.

This is a **hexagon**.
It has **6** sides.
It has **6** vertices.

© White Rose Maths 2020

5

Shape	Faces	Edges	Vertices
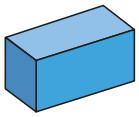 cuboid	6	12	8
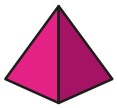 square-based pyramid	5	8	5

6 cube

7

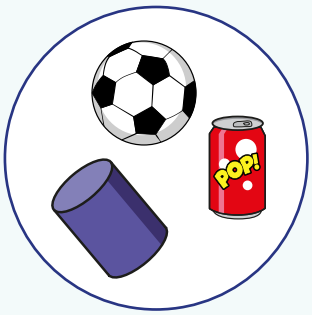

curved surfaces

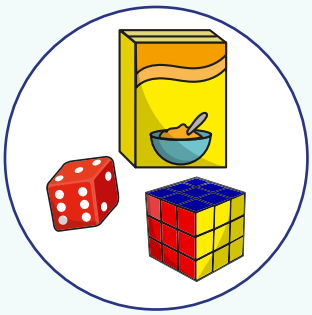

flat faces

© White Rose Maths 2020