2 MONEY

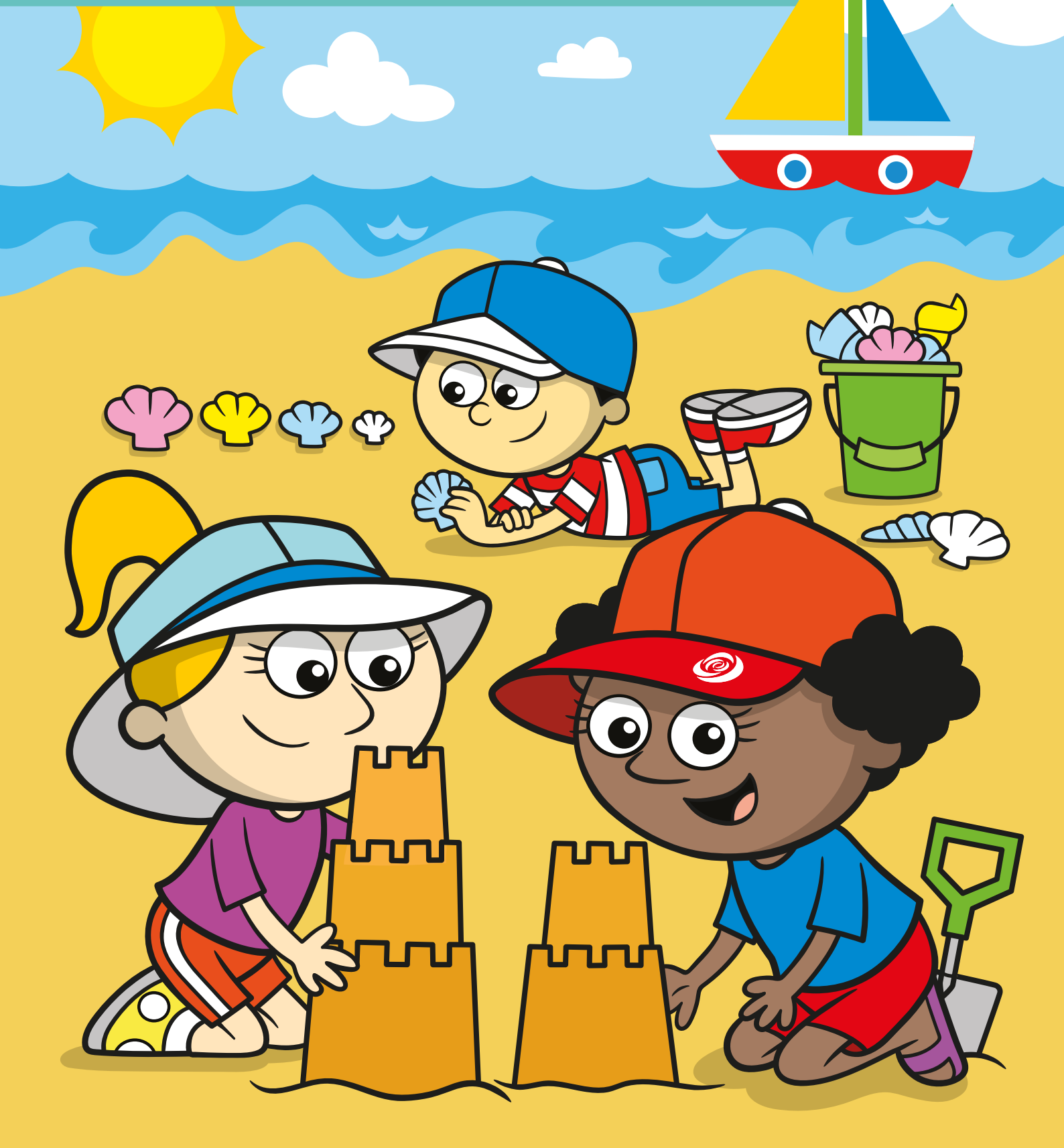

From White Rose Maths schemes for Year 2 Autumn Term

BLOCK 3 - MONEY

1 Count the money.

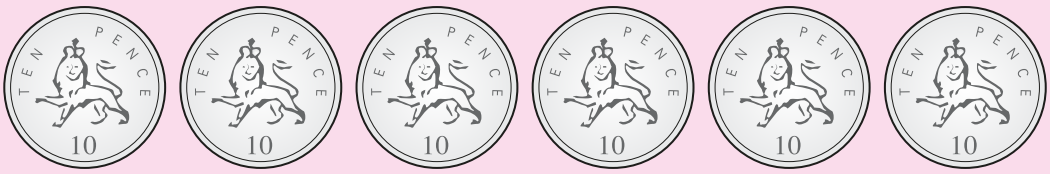

p

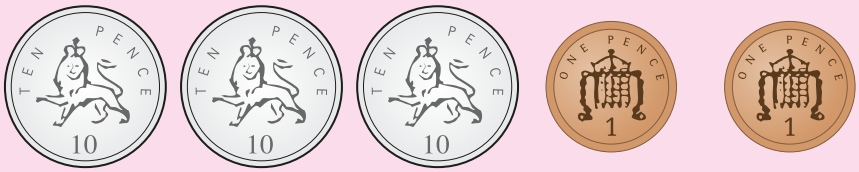

p

2 Dexter has this coin.

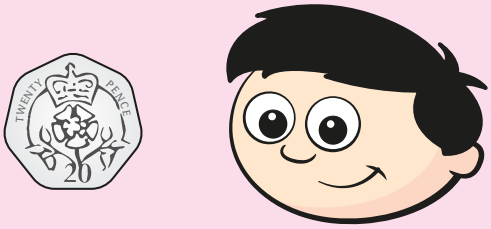

Alex has these coins.

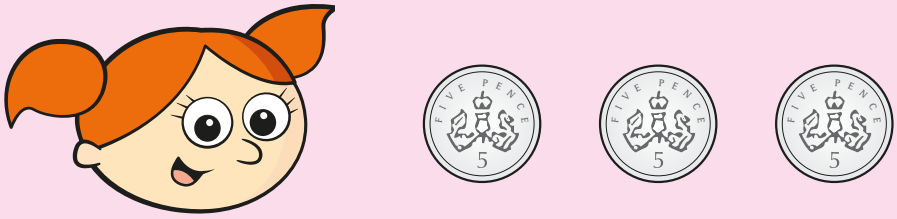

Who has the most money?

© White Rose Maths 2020

3 Match the money to the correct amount.

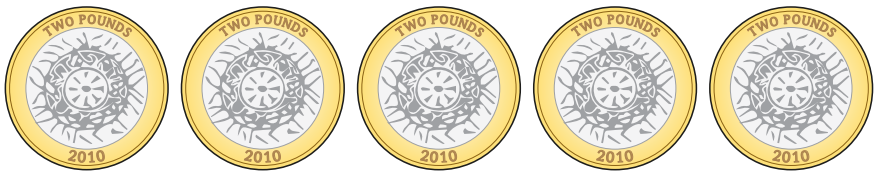

£20

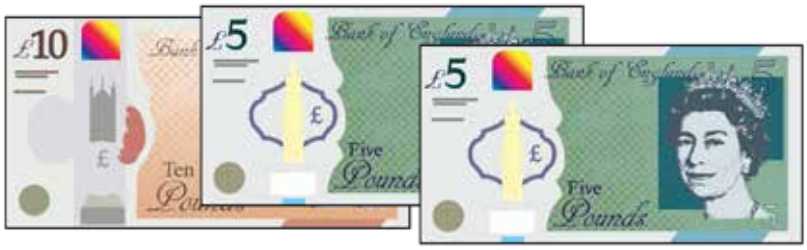

£5

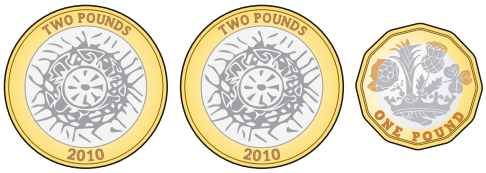

£10

4 Tick coins that make 72p.

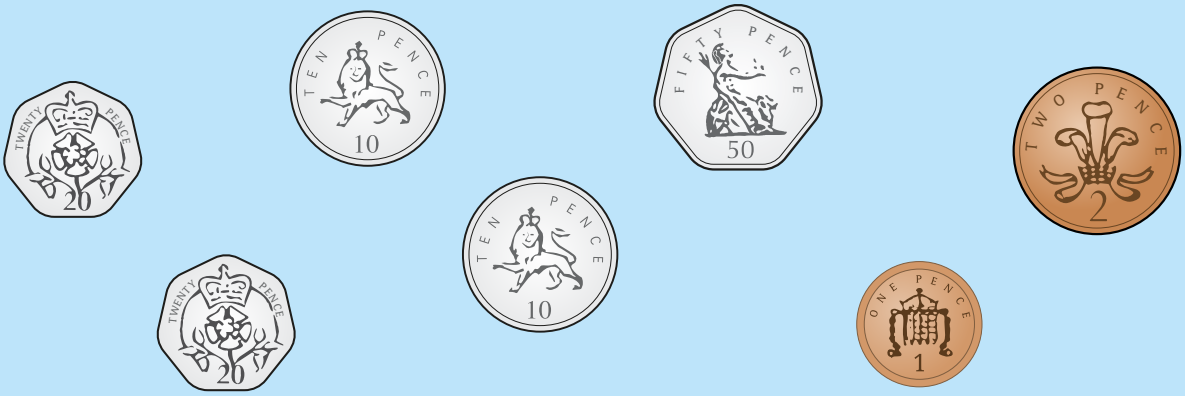

© White Rose Maths 2020

5

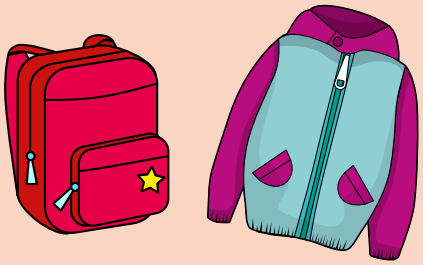

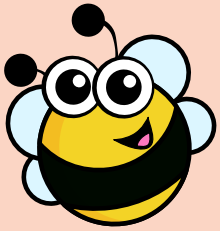

A bag costs £47

A coat costs £63

How much more does the coat cost?

6

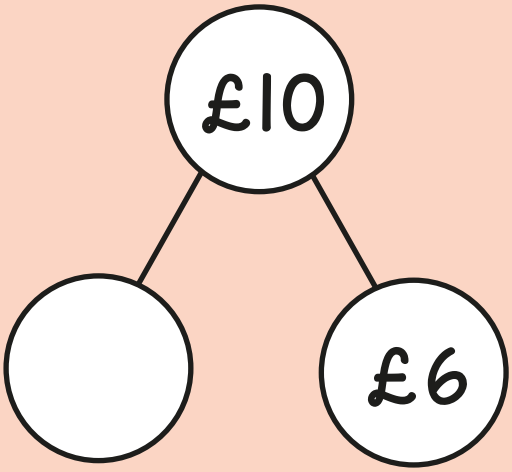

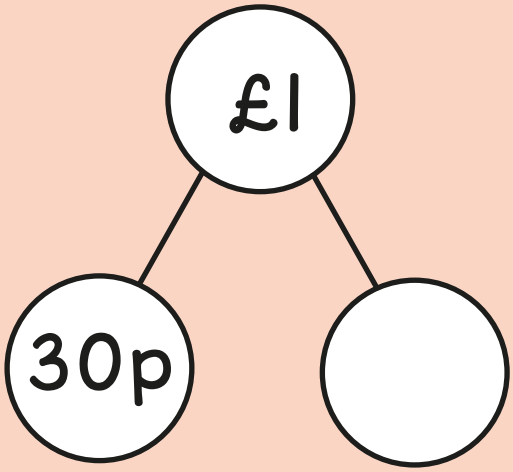

Complete the part-whole models.

© White Rose Maths 2020

7

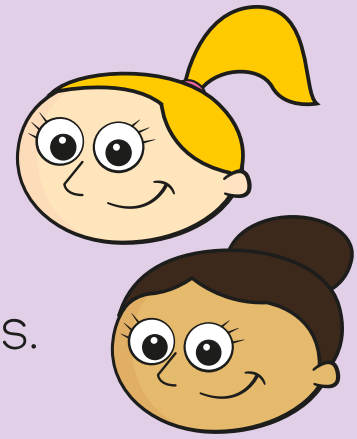

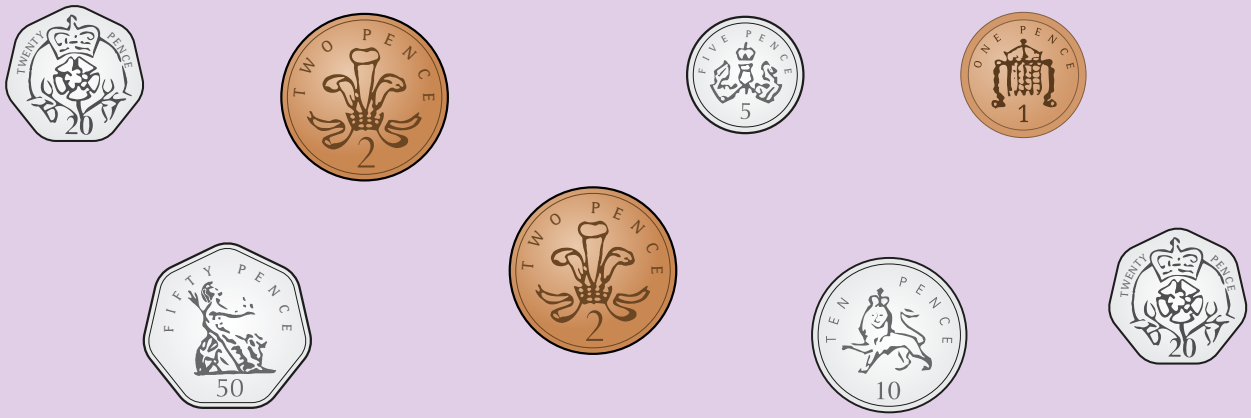

Eva has 80p.

Dora has 16p **more** than Eva.

Circle the coins that Dora has.

8

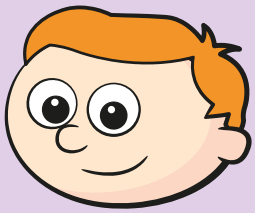

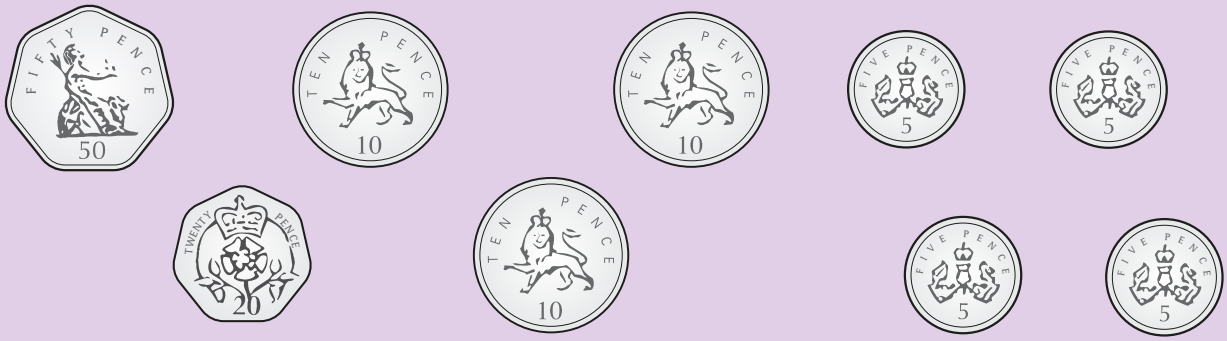

Ron has 40p in his money box.

He has exactly 6 coins.

Tick the coins in Ron's money box.

9

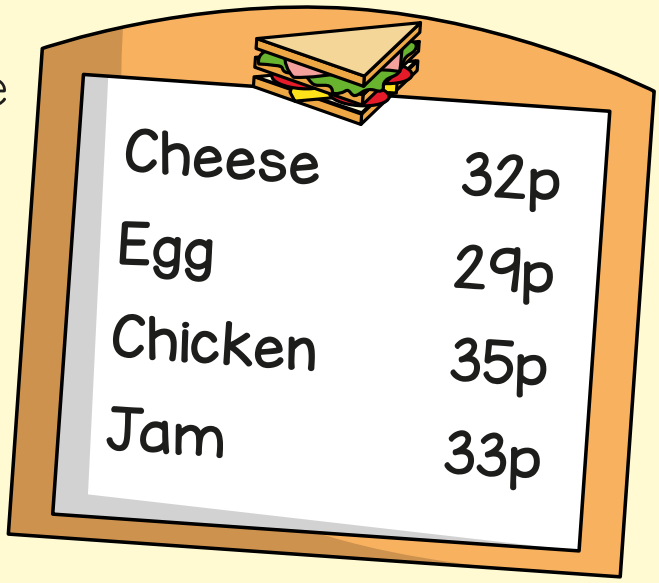

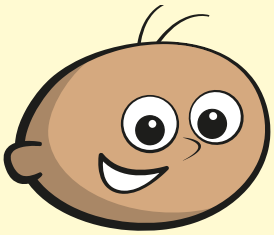

Here is a cafe price list for sandwiches.

Tommy buys two sandwiches.

The total cost is 68p.

Which two sandwiches does he buy?

_____ and _____

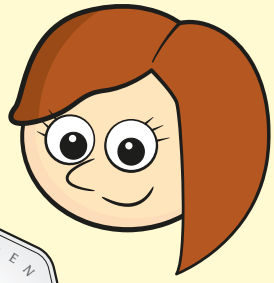

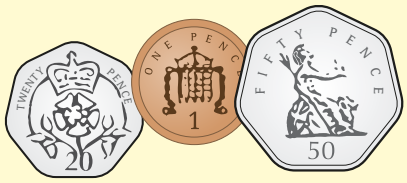

Rosie buys an egg sandwich.

She pays with a single coin.

Here is her change.

What coin did Rosie use to pay?

© White Rose Maths 2020

Answers

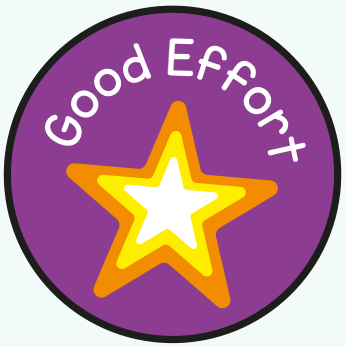

1. 60p
   32p

2. Dexter has the most money.

3. 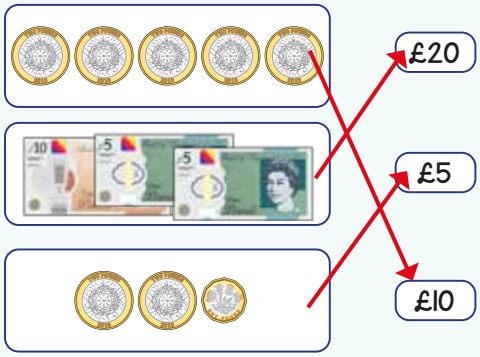

4. 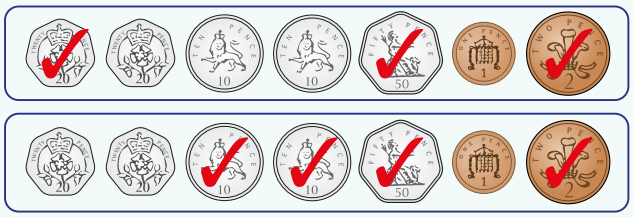

5. £16

6. 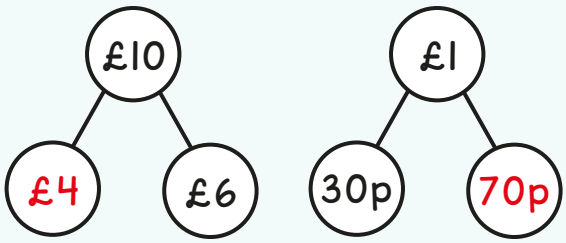

7. 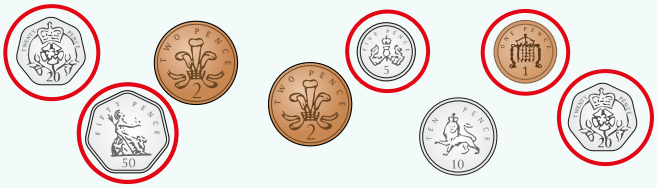

8. 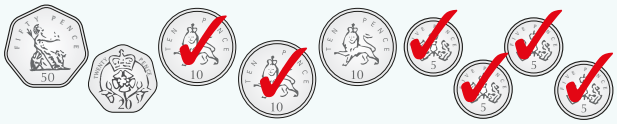

9. chicken and jam

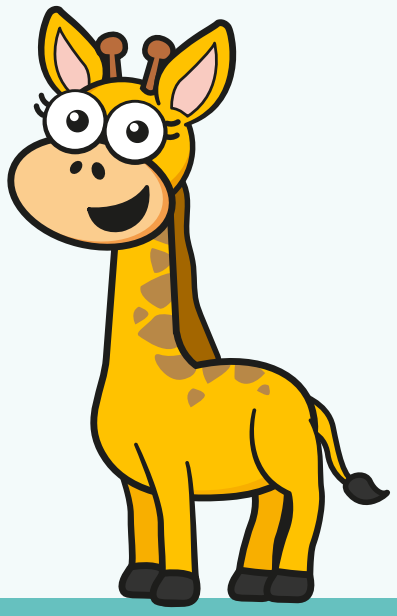

   Rosie used a £1 coin.

© White Rose Maths 2020