1 PLACE VALUE (WITHIN 20)

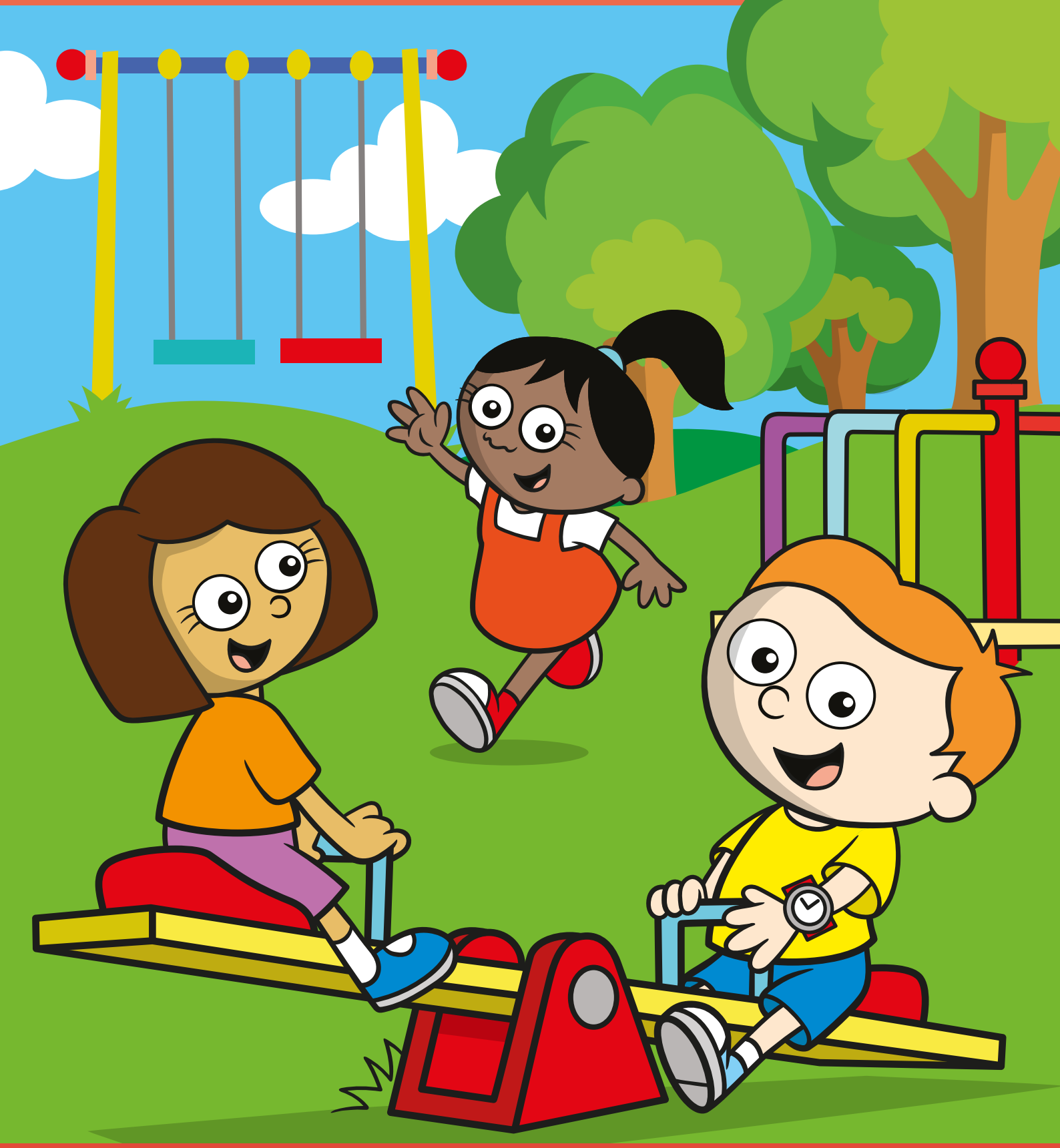

From White Rose Maths schemes for Year 1 Autumn Term

BLOCK 4 - PLACE VALUE (WITHIN 20)

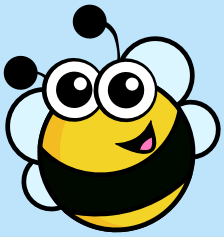

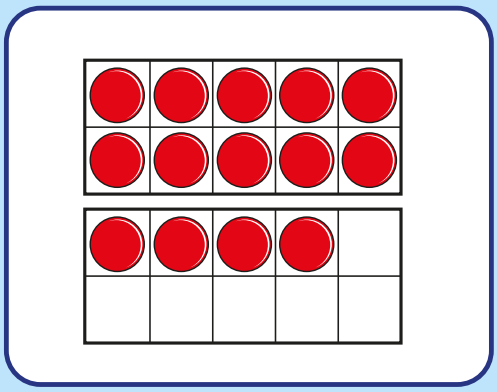

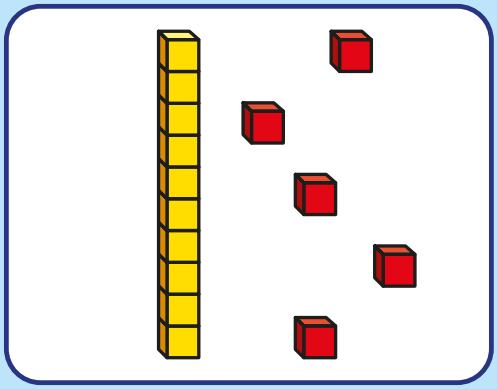

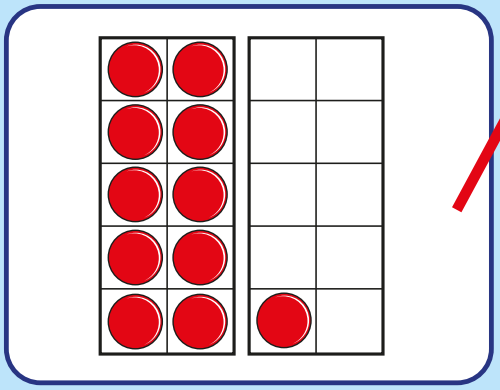

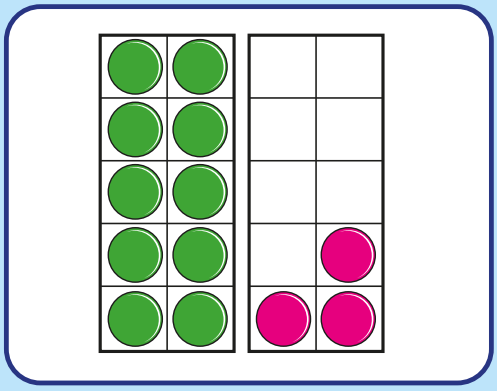

1 Match the representations to the numbers.
One has been done for you.

eleven

13

fifteen

14

© White Rose Maths 2020

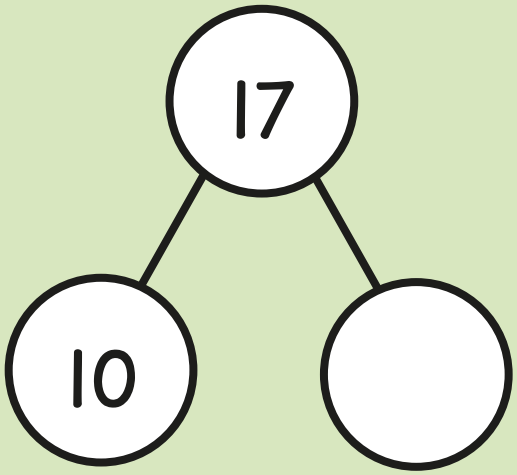

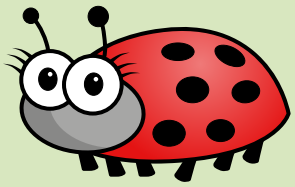

2 Complete the part-whole model.

3 Fill in the missing numbers.

11	12		14			

4 Draw counters to complete the table.

One less	Number	One more
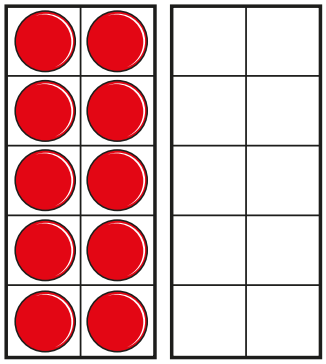	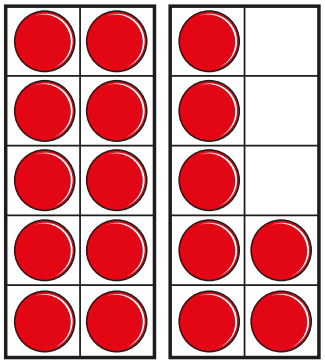	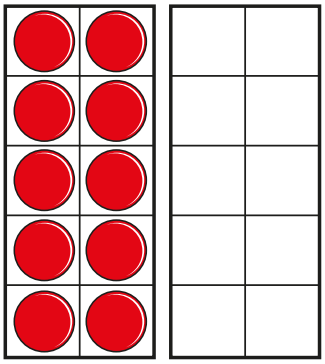

© White Rose Maths 2020

5

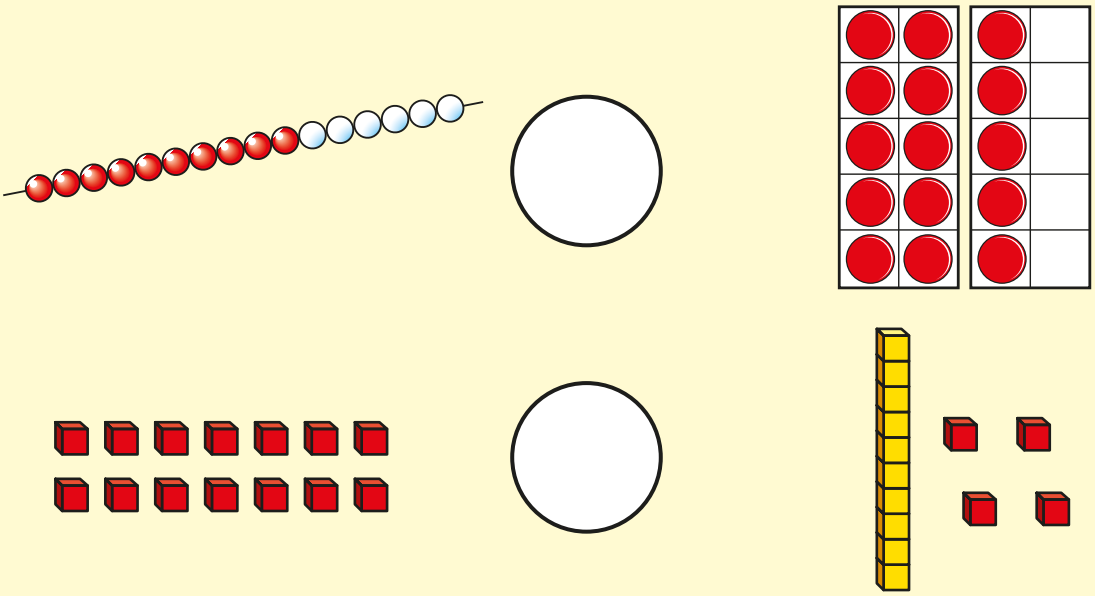

Write <, > or = to compare the representations.

6 Complete the sentences.

_____ is one more than eleven.

16 is one more than ☐

7

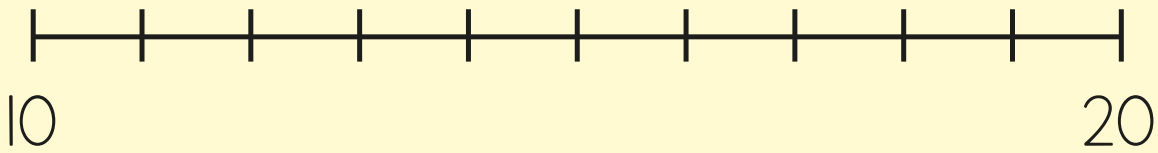

Draw an arrow to the number 18

© White Rose Maths 2020

8 Order the numbers from smallest to greatest.

18	11	15	14

smallest → greatest

9

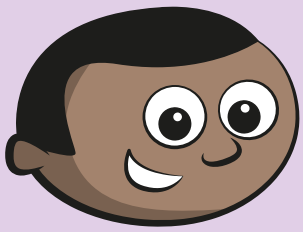

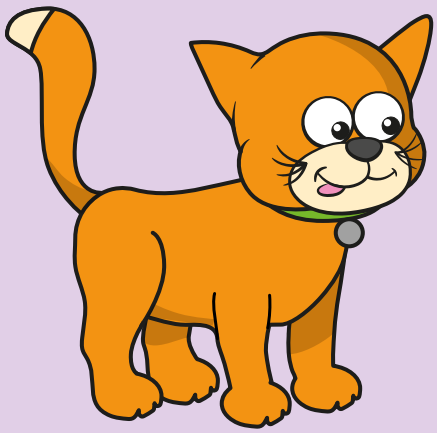

Mo

My number is less than 20, but greater than 15

What could Mo's number be?

Write two possible answers.

☐ or ☐

© White Rose Maths 2020

Answers

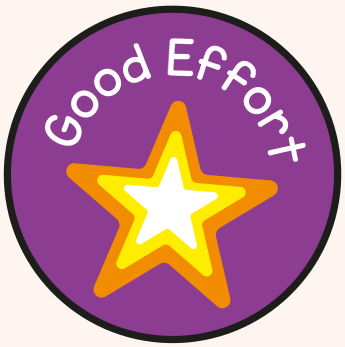

1

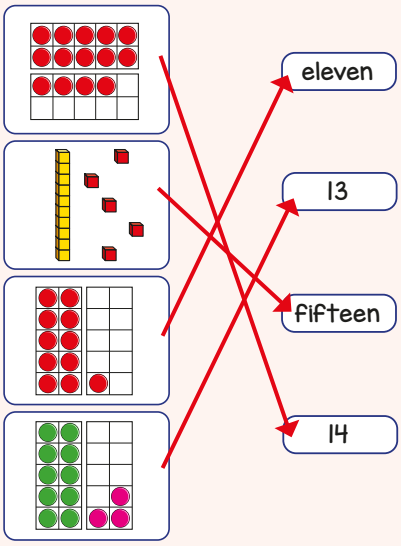

2

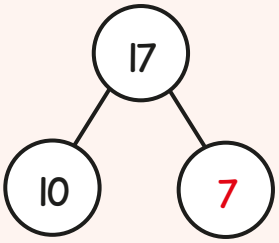

3

11	12	13	14	15	16	17

4

One less	One less	One more
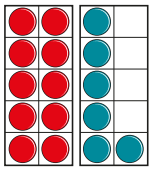	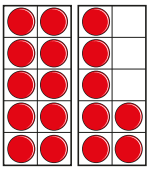	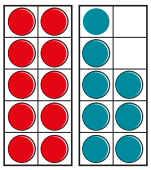

5

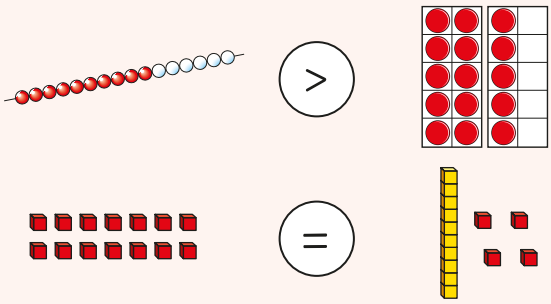

6 Twelve is one more than eleven.
16 is one more than 15

7

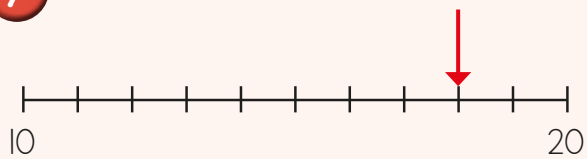

8 11, 14, 15, 18

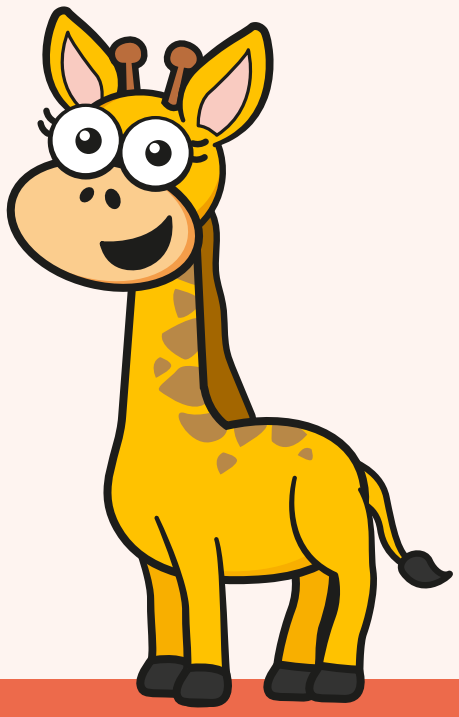

9 16, 17, 18, 19

© White Rose Maths 2020